PLANTS AROUND US

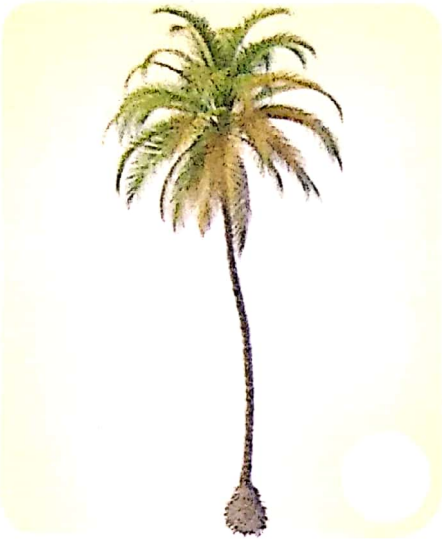

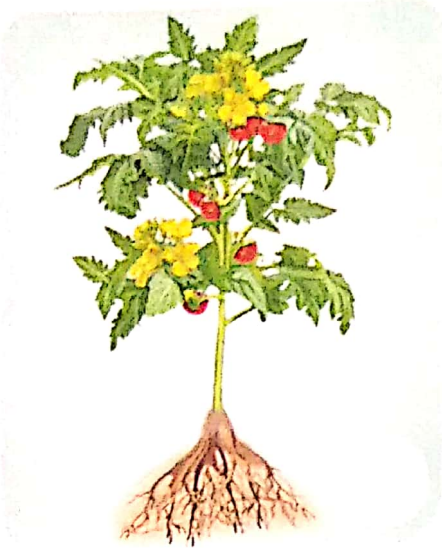

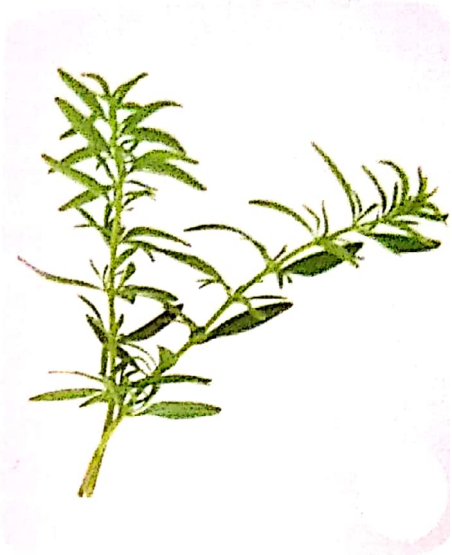

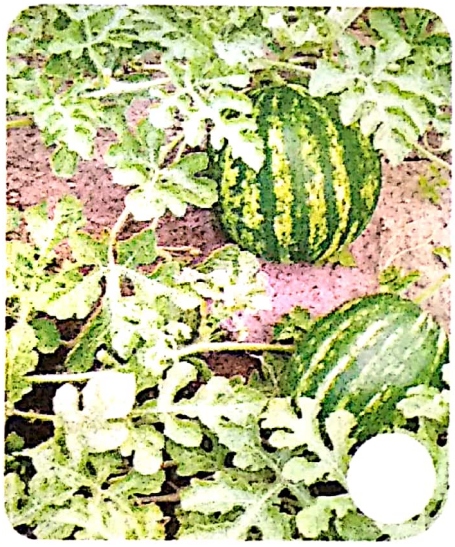

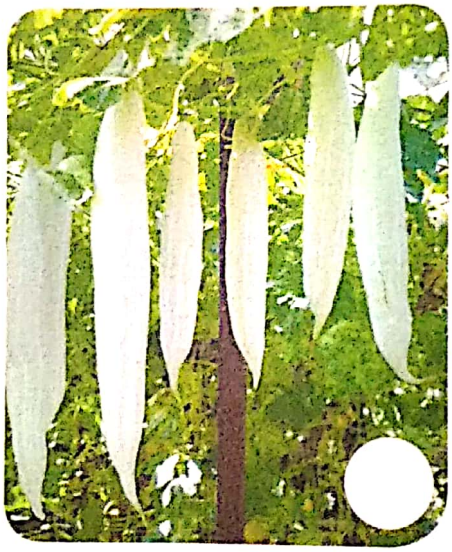

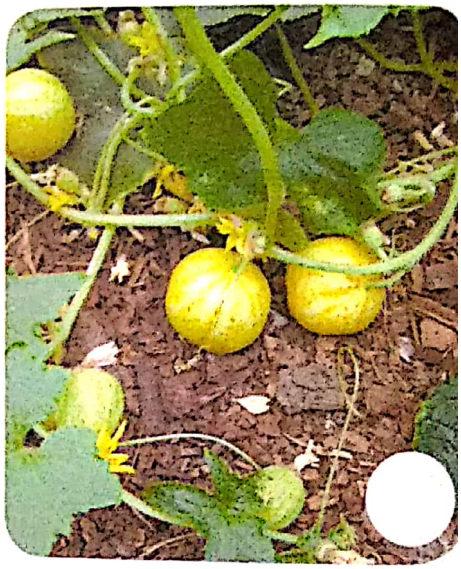

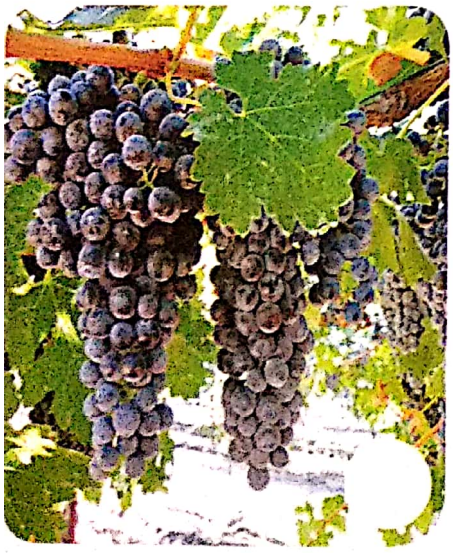

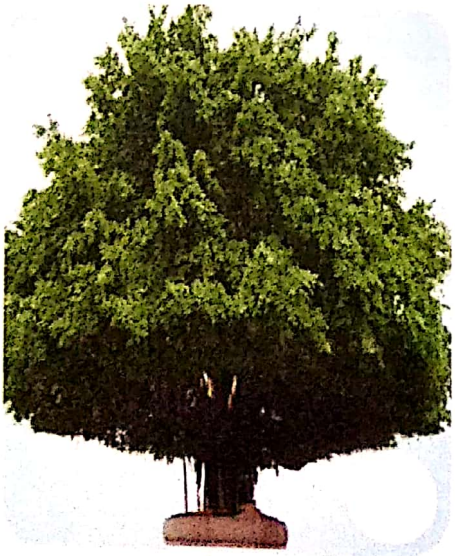

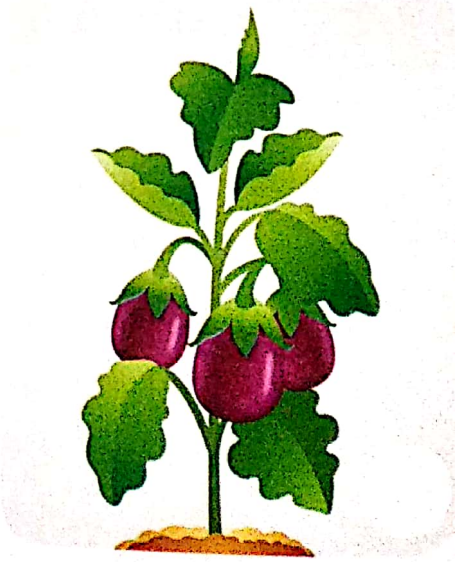

Put 'C' for creepers, 'L' for climbers, 'H' for herbs, 'S' for shrubs and 'T' for trees.

AstraGen

Scanned with CamScanner

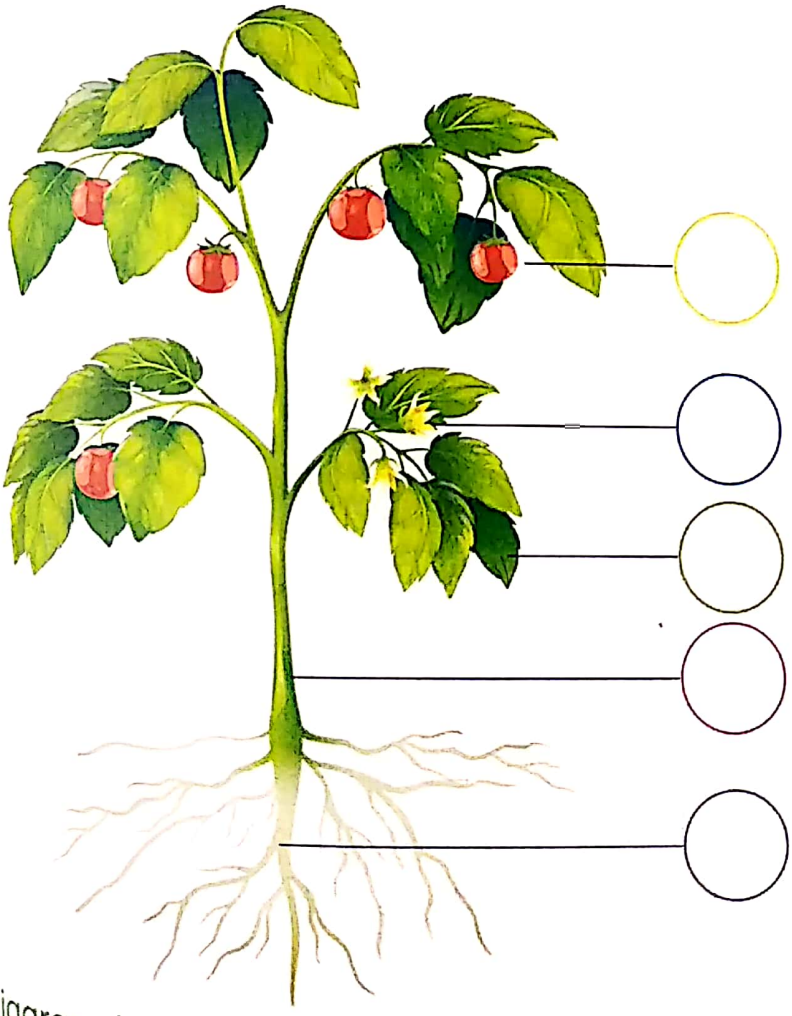

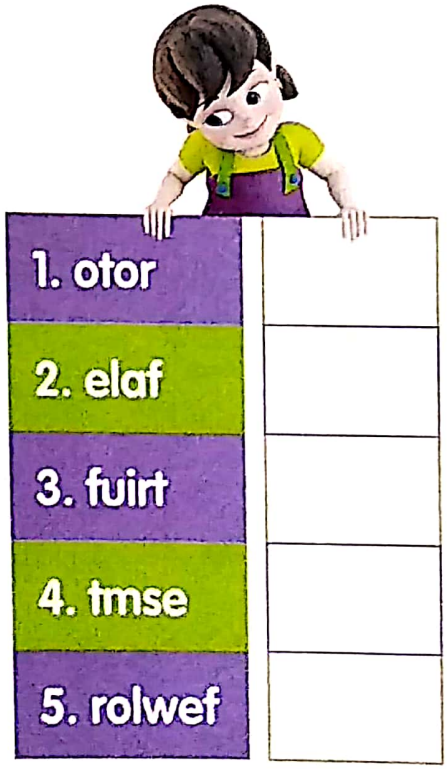

at the picture of a plant. The names of the parts are scrambled. Put the right
ber against the part in the picture.

he diagram below shows the growth of a young plant with two missing stages
X and Y. Which of the following shows the correct stages for X and Y. Tick (✓) them.

Scanned with CamScanner

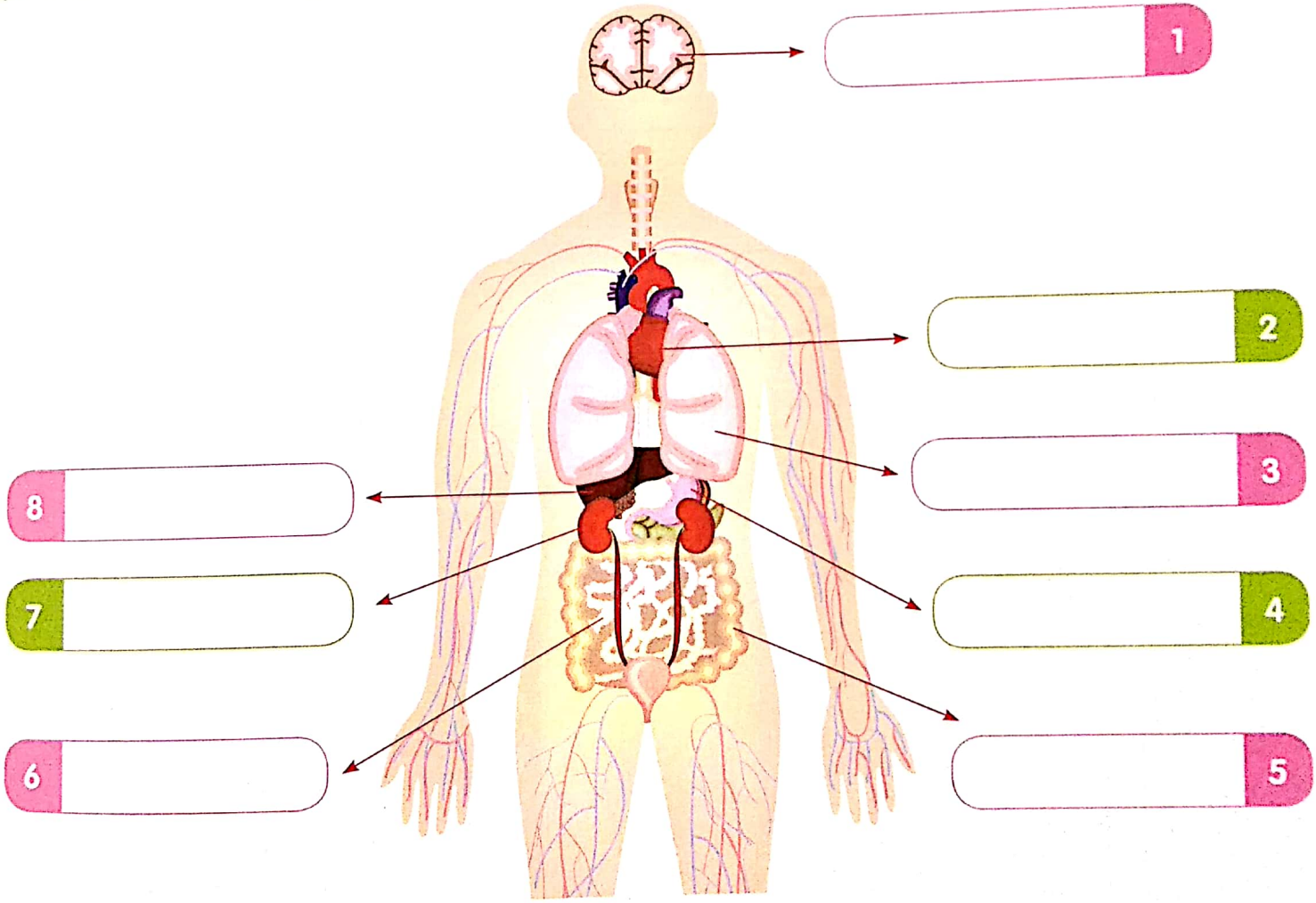

Name the internal organs in the human body picture.

Scanned with CamScanner

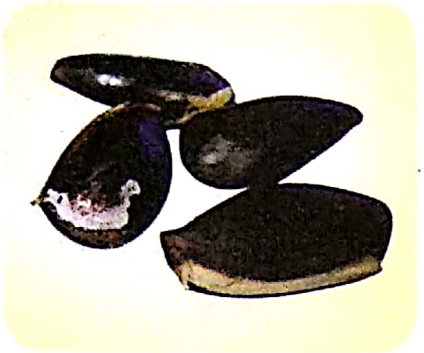

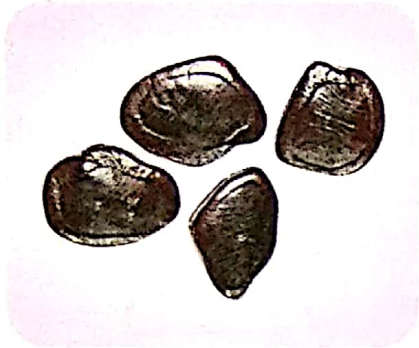

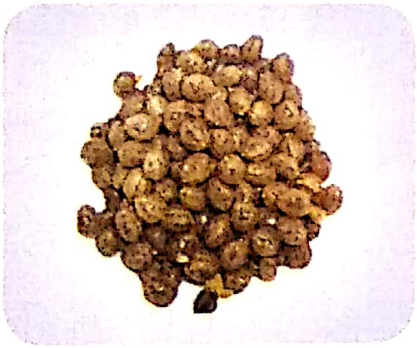

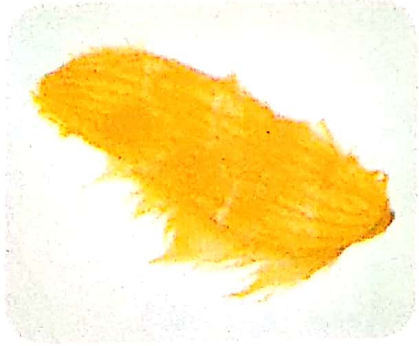

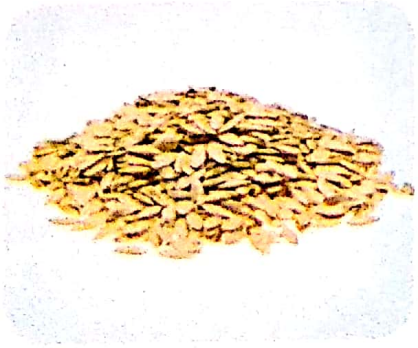

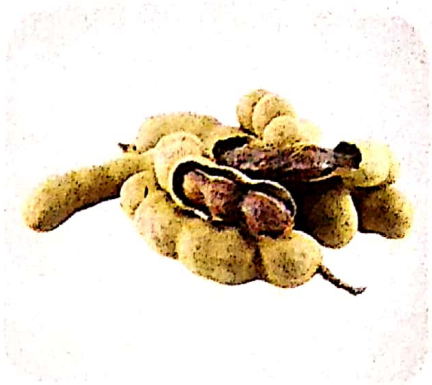

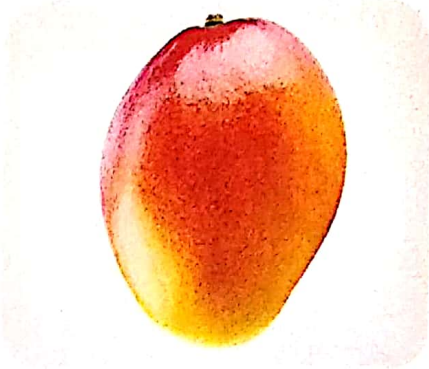

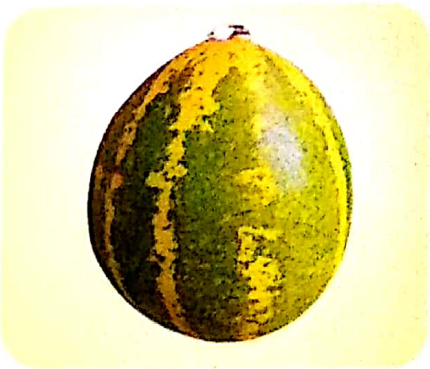

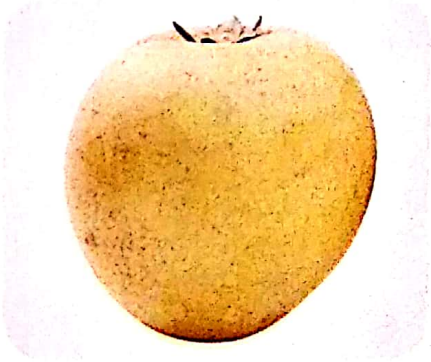

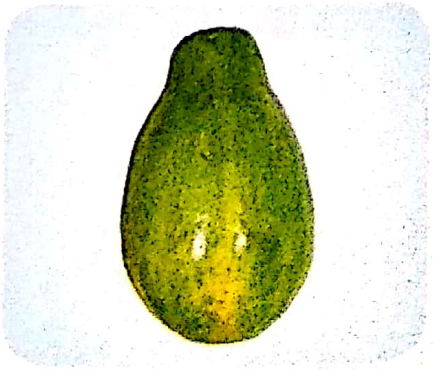

Match the seeds to their fruits.

PROJECT Create a zoo made of leaves. Collect different leaves of plants

Scanned with CamScanner