Grade 3

Term 2

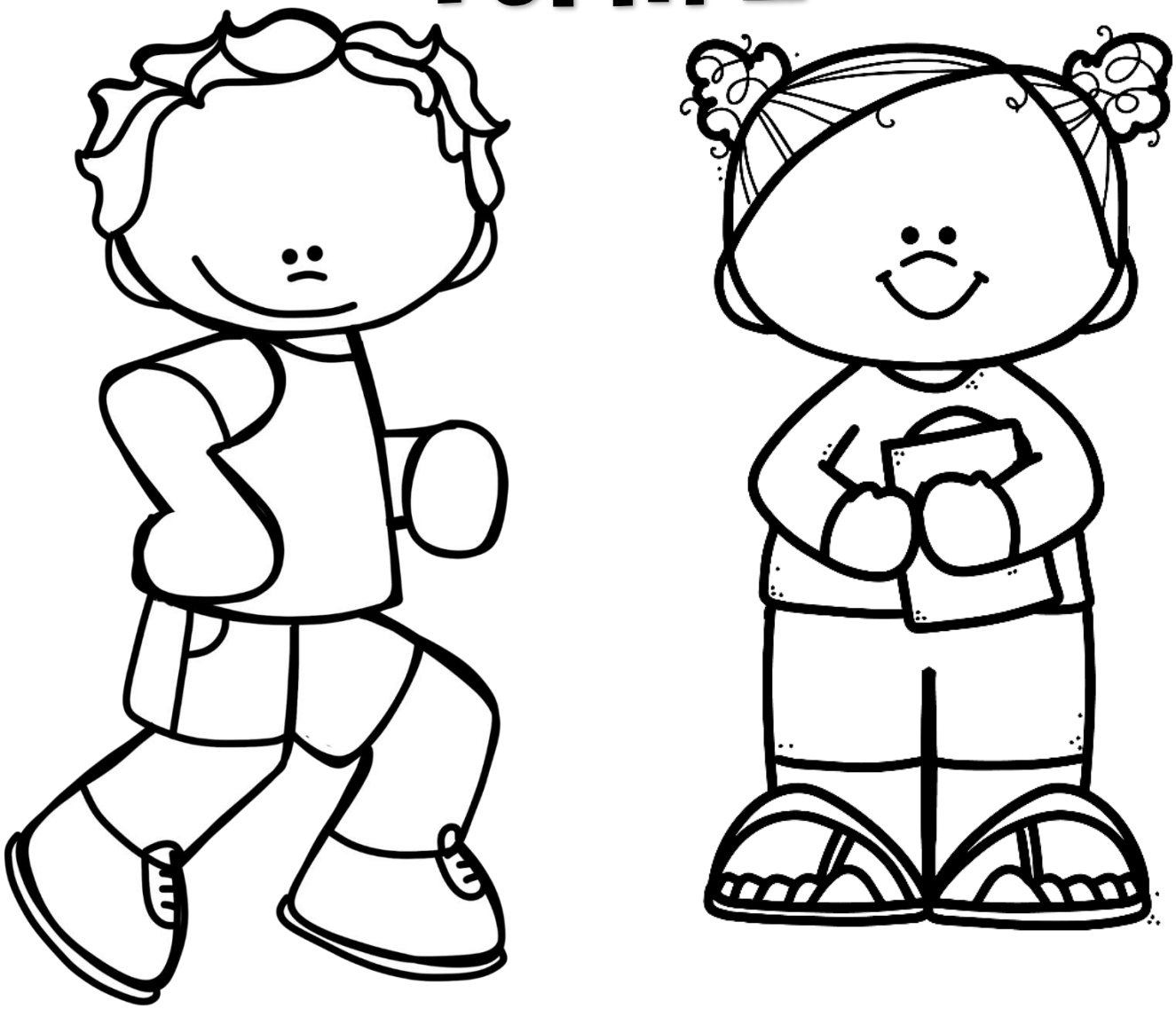

A little help while I'm at home.

Multiply:

Example:

23 x 2 = 46
20 x 2 = 40
3 x 2 = 6

1. 32 x 3 = _____

2.

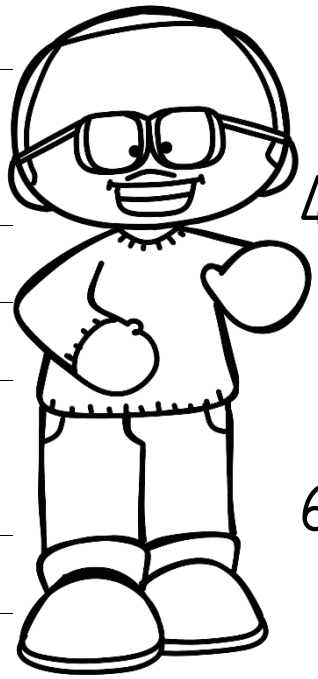

15 x 2 = _____

3. 23 x 4 = _____

4. 31 x 5 = _____

5. 46 x 2 = _____

6. 28 x 3 = _____

Number names:

243 → _____

156 → _____

237 → _____

198 → _____

Odd or even:

234 → _____

147 → _____

125 → _____

298 → _____

Round off:

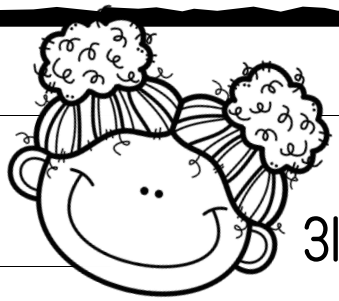

Jump to the closest ten.

57 → _____ 31 → _____

92 → _____ 65 → _____

Objects:

Object:	Name:	Object:	Name:
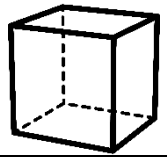		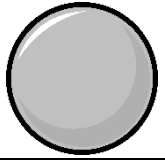	
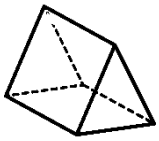		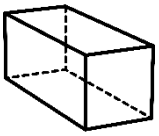	
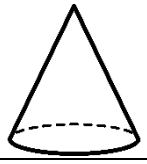		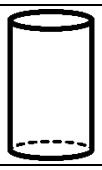	
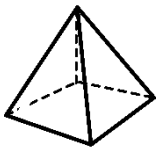		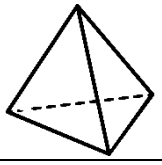	

Word sum:

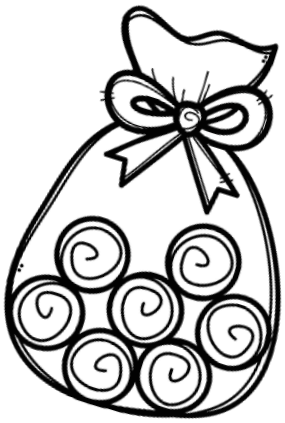

I bought a packet of red and green sweets. There are 124 red sweets and 241 green sweets in the packet. How many sweets are there altogether?

Phonics:

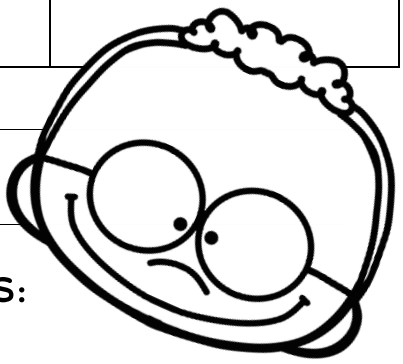

Read and write the following list of phonics words:

-ow-	Write it:	-ou-	Write it:
how	_____	house	_____
clown	_____	scout	_____
brown	_____	ground	_____
howl	_____	hour	_____
crowd	_____	count	_____
flower	_____	cloud	_____
town	_____	shout	_____
gown	_____	mouth	_____
		around	_____
		found	_____

Phonics sentences:

Write sentences using the following words:

1. clown, mouth

2. found, brown

3. town, count

_____

_____

4. flower, hour

_____

_____

Nouns:

Nouns are words that name people, places or things. Anything you can see, touch or feel is a noun.

Circle the words that are nouns:

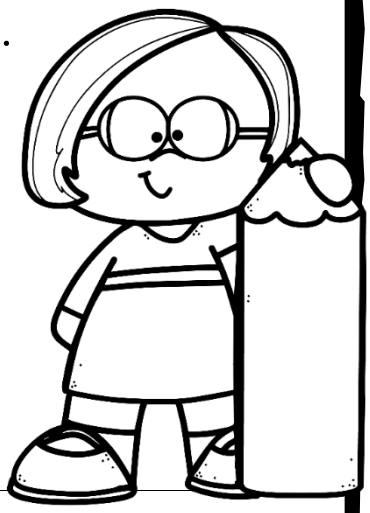

table	swim	sleep	house
orange	boy	eat	play

Plurals:

A plural is a word that shows that there is more than one person, animal, place or thing. With most nouns, you simply add an -s.

Example: 1 cat → 2 cats

1 book → 2 _____ 1 house → 2 _____

1 apple → 2 _____ 1 dog → 2 _____

1 bag → 2 _____ 1 chair → 2 _____

Past tense:

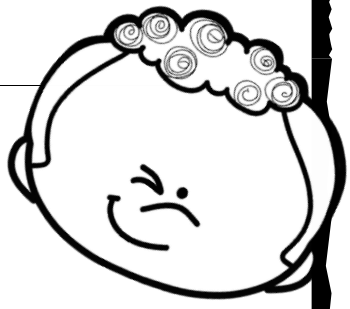

Rewrite these sentences in the past tense:

1. The cat sits on the chair in the kitchen.

2. Vuyo walks to the shop every Saturday.

3. My mother buys bread every day.

4. My brother plays with his truck.

Handwriting:

Copy the following letters:

A a

B b

b c

D d

Calculate:

Example:

124 + 231	= 355	354 - 213	= 141
100 + 200	= 300	300 - 200	= 100
20 + 30	= 50	50 - 10	= 40
4 + 1	= 5	4 - 3	= 1

1. 162 + 325 = _____

2. 436 - 214 = _____

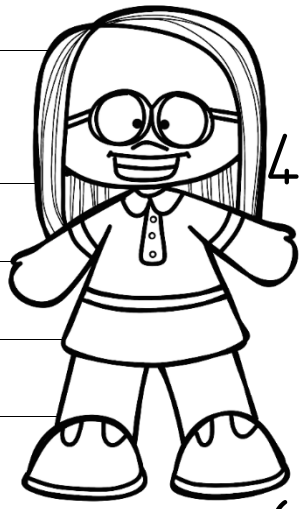

3. 324 + 152 = _____

4. 387 - 245 = _____

5. 246 + 232 = _____

6. 245 - 123 = _____

Place value:

Is the underlined digit a hundred, ten or unit?

159 → _____

258 → _____

456 → _____

367 → _____

Value:

How much is the underlined digit worth?

356 → _____

158 → _____

267 → _____

315 → _____

3 More:

156 → _____ 453 → _____

267 → _____ 219 → _____

Measurement:

Use your ruler to measure these lines.

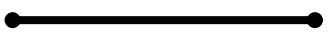 = _____ cm

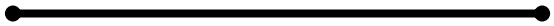 = _____ cm

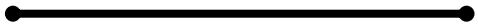 = _____ cm

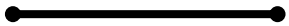 = _____ cm

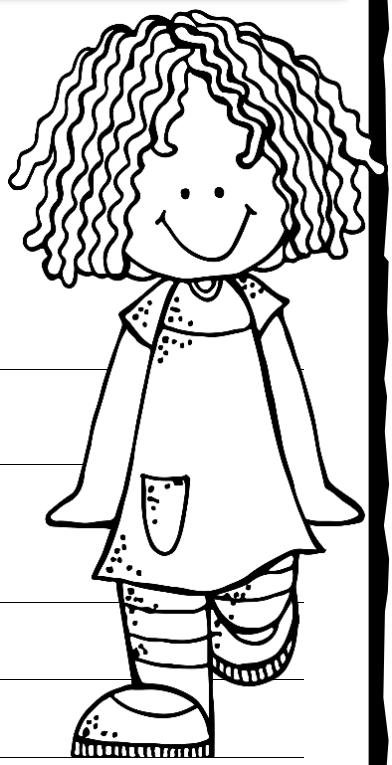

Money:

R4 + R2 + R1 + 50c + 20c = _____

R9 - R4 - R3 - R1 - 50c = _____

Word sum:

I have R20 to use at the tuck shop. If I buy a packet of chips for R5 and a juice for R6, how much money will I spend and how much will I have left?

Klanke:

Lees en skryf die volgende woorde:

	Woord:	Skryf:	Engels:
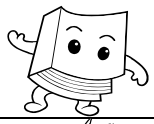	sien	_____	see
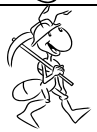	mier	_____	ant
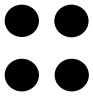	vier	_____	four
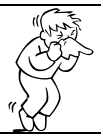	nies	_____	sneeze
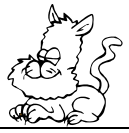	dier	_____	animal
Waar is <u>die</u> bal?	die	_____	the
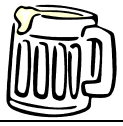	bier	_____	beer
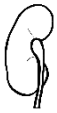	nier	_____	kidney

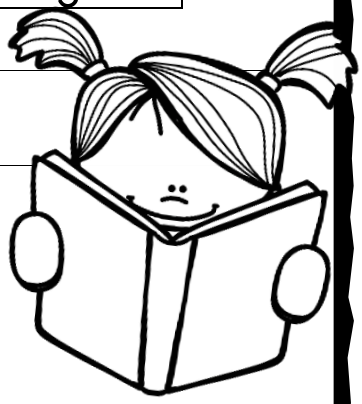

Klankesinne:

Skryf sinne met die volgende woorde:

1. sien

_____

_____

2. vier

_____

_____

Verlede tyd:

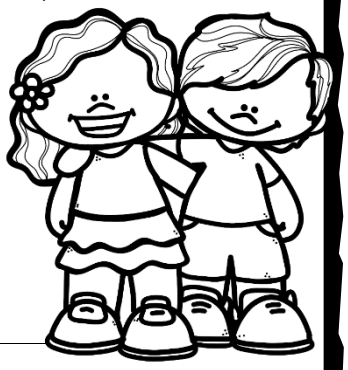

Verlede tyd is past tense in Afrikaans. Look at the following example to see how to change the sentences into the past tense correctly.

Example:

Die hond sit. → Die hond het gesit.

1. Die man loop.

2. Die kinders sing.

3. Die vrou kook kos.

Handwriting:

Copy the following letters:

E e

F f

G g

H h

Double:

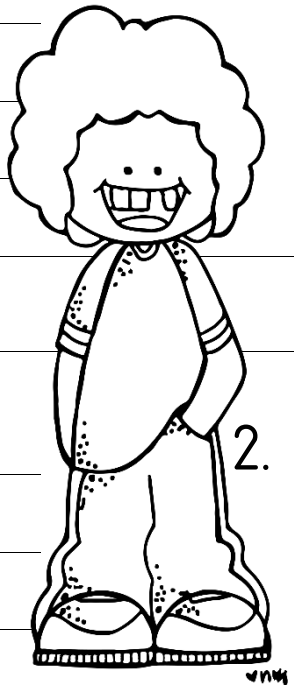

Example:

234 → 468
200 → 400
30 → 60
4 → 8

1. 213 → _____

2. 142 → _____

3. 164 → _____

4. 248 → _____

Halve:

Example:

482 → 241
400 → 200
80 → 40
2 → 1

1. 264 → _____

2. 428 → _____

3. 126 → _____

4. 642 → _____

Break up:

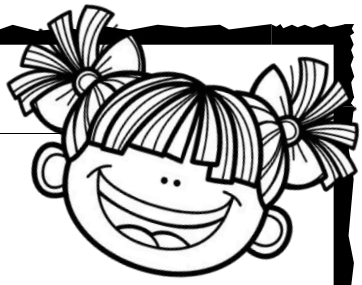

327 = _____ + _____ + _____

146 = _____ + _____ + _____

573 = _____ + _____ + _____

289 = _____ + _____ + _____

Big to small:

231, 312, 123, 213, 321, 132.

_____, _____, _____, _____, _____, _____.

87, 45, 97, 32, 12, 178.

_____, _____, _____, _____, _____, _____.

Fractions:

What are these fractions showing?
halves, thirds, quarters, fifths, sixths or eighths

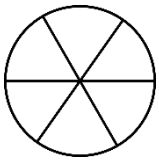		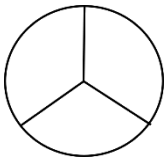	
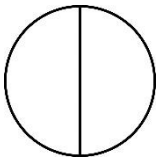		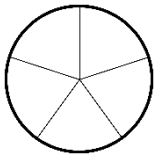	
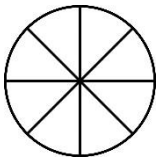		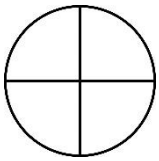	

Word sum:

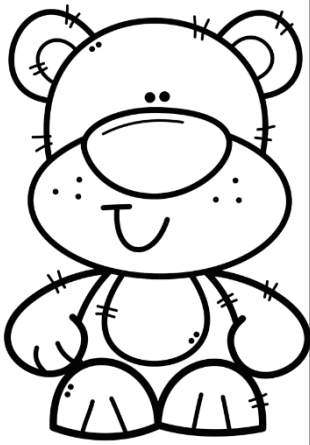

Our class collected 136 teddy bears for a children's home. If we collect twice as many next term, how many would we need to collect?

Graph: _____

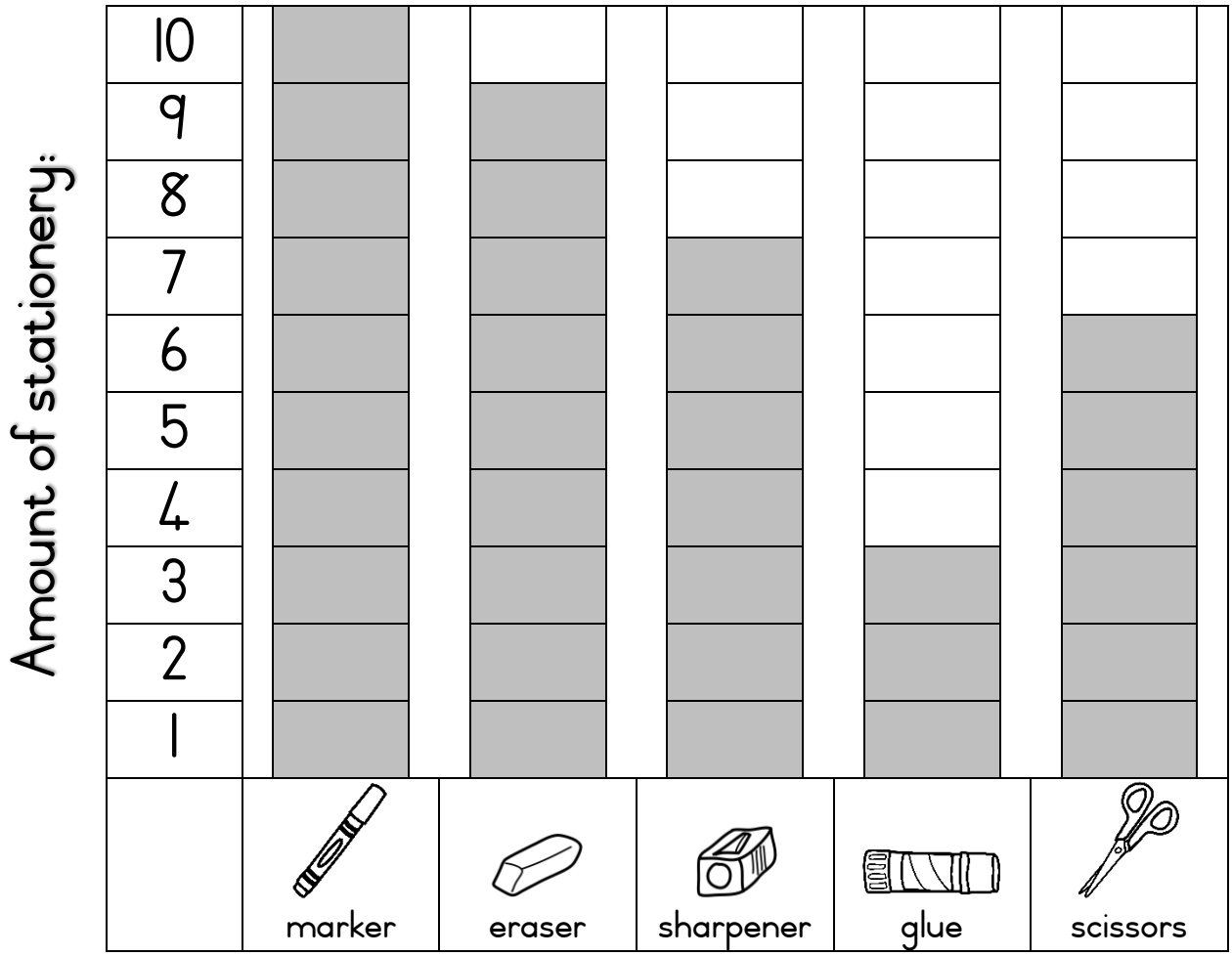

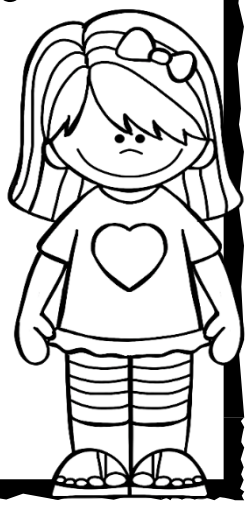

Look at the graph and answer the following questions:

1. Which item of stationery is there the most of?

   _____

2. Which item of stationery is there the least of?

   _____

3. How many markers and scissors are there altogether?

   _____

4. How many items of stationery were counted?

   _____

5. What is the difference between the amount of sharpeners and the amount of glue sticks?

   _____

Phonics:

Read and write the following list of phonics words:

-a-	Write it:	-au-	Write it:
ball	_____	autumn	_____
fall	_____	haul	_____
call	_____	August	_____
recall	_____	haunt	_____
stall	_____	taught	_____
hall	_____	caught	_____
wall	_____	saucer	_____
mall	_____	daughter	_____

Phonics sentences:

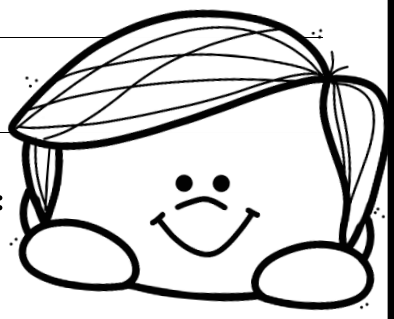

Write sentences using the following words:

1. caught, ball

2. call, daughter

3. August, hall

_____

_____

4. taught, wall

_____

_____

Proper Nouns:

Proper nouns are special names given to people, places or things. They are always spelt with a capital letter.

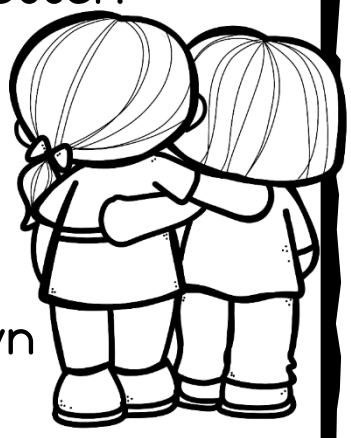

Circle the words that are proper nouns:

John	jump	Monday	girl
read	Toyota	school	Cape Town

Plurals:

A plural is a word that shows that there is more than one person, animal, place or thing. If the word ends in s, ch, sh, x or z then add -es.

Example: 1 bus → 2 bus<u>es</u>

1 match → 2 _____ 1 bush → 2 _____

1 wish → 2 _____ 1 box → 2 _____

1 fox → 2 _____ 1 bunch → 2 _____

Present tense:

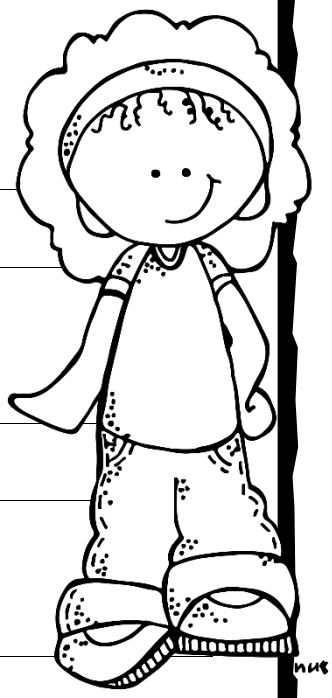

Rewrite these sentences in the present tense:

1. I ate a strawberry ice-cream.

2. She wrote a letter to her friend.

3. We cleaned our room.

4. My dad mowed the lawn on Saturday.

Handwriting:

Copy the following letters:

I i

J j

K k

L l

Comprehension:

Read the following text and answer the questions that follow.

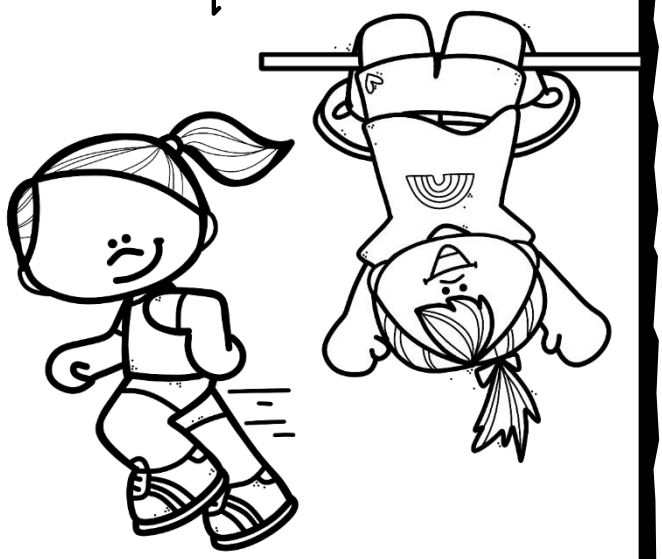

Staying healthy is so important. We keep our bodies healthy by eating healthy foods, drinking water and being active.

Fruits and vegetables give us vitamins and minerals. These vitamins and minerals protect us from getting ill. Meat, nuts and beans give us protein. Protein helps us build strong muscles. Dairy products give us calcium. Calcium keeps our teeth and bones strong.

We must also keep our bodies active by doing enough exercise. Going to the park, jogging, running and playing are all types of exercise.

1. What do we get from fruits and vegetables?

   _____

2. Meat, nuts and beans give us _____.
3. What should we eat to have strong teeth and bones?

   _____

4. Name 3 types of exercise:

   _____

Counting:

245, 250, 255, _____, _____, _____, _____, _____.

362, 364, 366, _____, _____, _____, _____, _____.

123, 126, 129, _____, _____, _____, _____, _____.

284, 288, 292, _____, _____, _____, _____, _____.

135, 145, 155, _____, _____, _____, _____, _____.

300, 350, 400, _____, _____, _____, _____, _____.

Train sums:

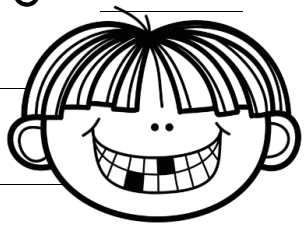

25 + 5 → _____ + 10 → _____ - 3 → _____ + 5 = _____

98 - 8 → _____ + 10 → _____ - 20 → _____ + 5 = _____

5 Less:

235 → _____ 362 → _____

148 → _____ 210 → _____

Divide:

Yummy, yummy. The answer is in my tummy.

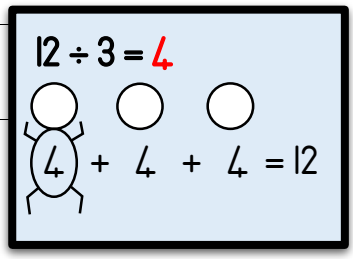

Example:

1.

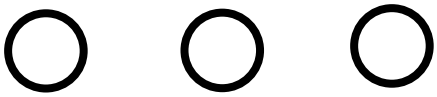

15 ÷ 3 = _____

2.

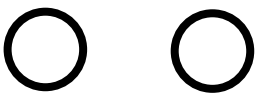

24 ÷ 2 = _____

Time:

Match the analogue clocks to the digital clocks.

Analogue clock:	Digital clock:
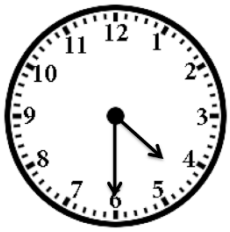	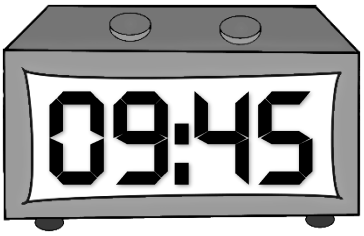
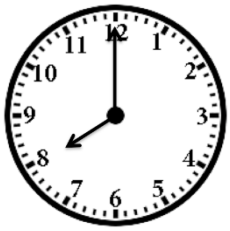	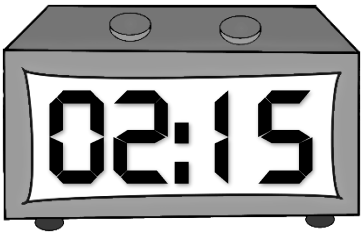
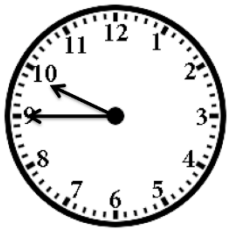	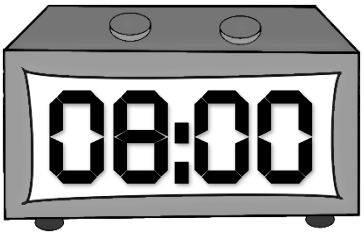
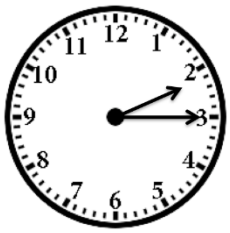	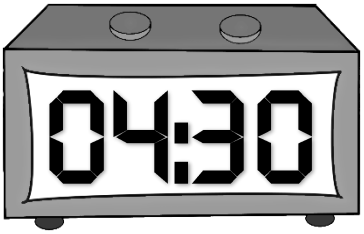

Word sum:

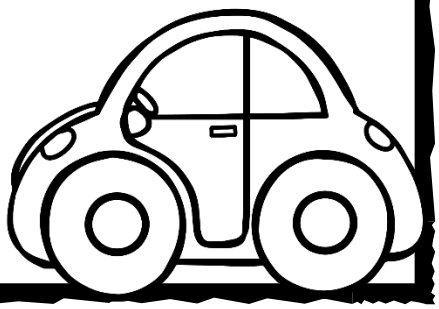

There are 12 cars in the parking lot. If each car has 4 wheels and a spare wheel, how many wheels are there altogether?

Patterns:

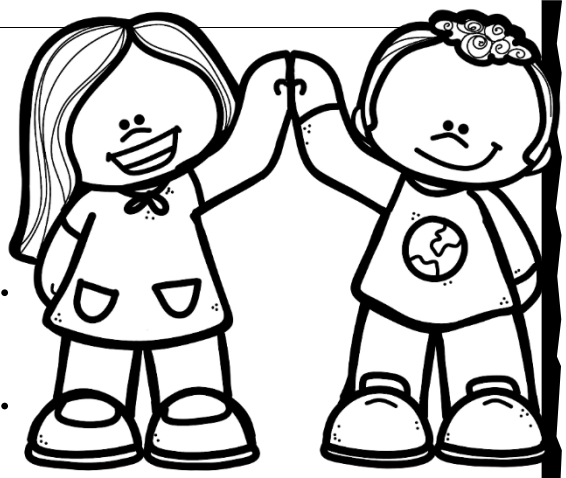

Complete the following patterns:

☺, ●, □, _____, _____, _____.

♦, ♦, ❀, _____, _____, _____.

Quick sums:

Do these sums as quickly as you can:

1. 15 + 5 = _____
2. 24 + 3 = _____
3. 10 + 18 = _____
4. 9 + 15 = _____
5. 21 + 6 = _____
6. 28 - 14 = _____
7. 16 - 3 = _____
8. 27 - 15 = _____
9. 11 - 2 = _____
10. 23 - 16 = _____

1. 10 + 30 = _____
2. 20 + 40 = _____
3. 50 + 20 = _____
4. 40 + 60 = _____
5. 80 + 10 = _____
6. 90 - 30 = _____
7. 70 - 50 = _____
8. 100 - 10 = _____
9. 40 - 20 = _____
10. 60 - 40 = _____

Klanke:

Lees en skryf die volgende woorde:

	Woord:	Skryf:	Engels:
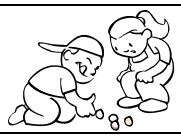	boet	_____	brother
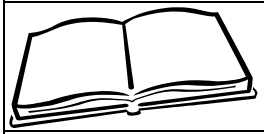	boek	_____	book
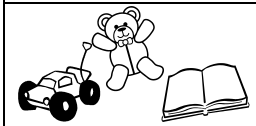	goed	_____	good or things
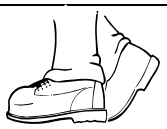	voet	_____	foot
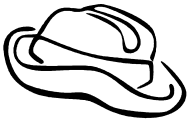	hoed	_____	hat
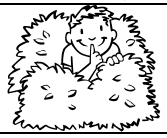	loer	_____	peep
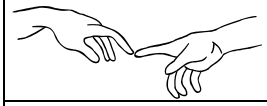	voel	_____	feel
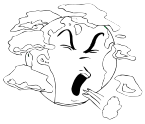	hoes	_____	cough

Klankesinne:

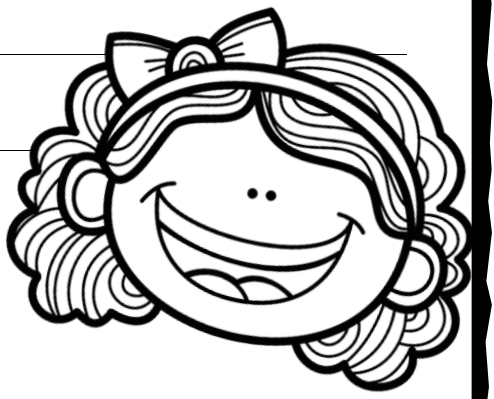

Skryf sinne met die volgende woorde:

1. boek

_____

_____

2. hoed

_____

_____

Verlede tyd:

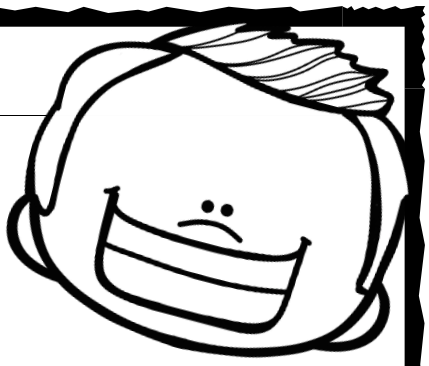

Example:

Oom Piet lees die boek. → Oom Piet het die boek gelees.

1. Fred loop in die straat.

2. Pappa praat met mamma.

3. Zack gooi die bal.

Handwriting:

Copy the following letters:

M m

N n

O o

P p

Healthy or unhealthy?

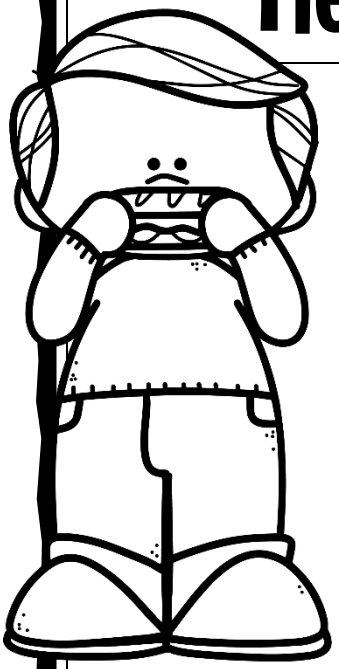

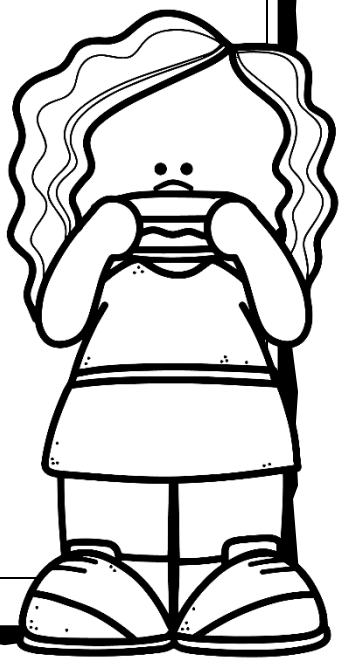

Healthy	Unhealthy

Multiply:

1. 43 x 3 = _____

2.

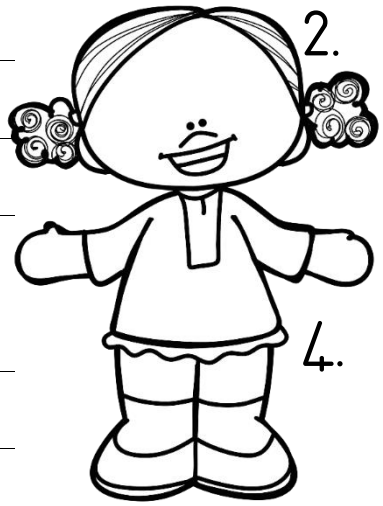

25 x 2 = _____

3. 16 x 4 = _____

4. 52 x 5 = _____

5. 38 x 2 = _____

6. 34 x 3 = _____

Number names:

365 → _____

258 → _____

196 → _____

347 → _____

Odd or even:

153 → _____

358 → _____

236 → _____

192 → _____

Round off:

132 → _____ 167 → _____

256 → _____ 349 → _____

Objects:

Match the object to the faces it has:

Object:
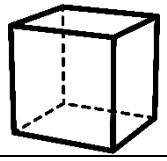
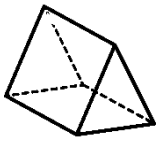
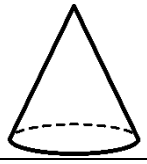
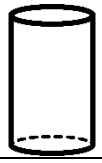

Faces:
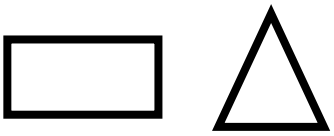
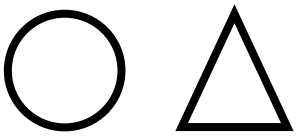
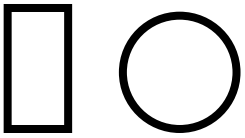
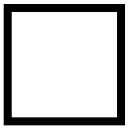

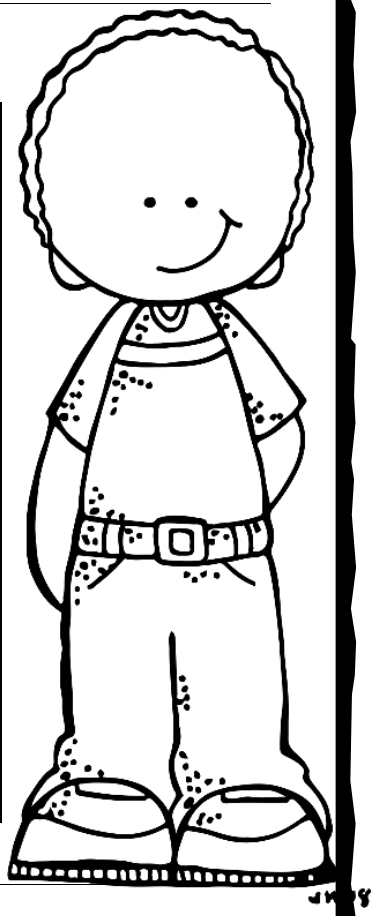

Word sum:

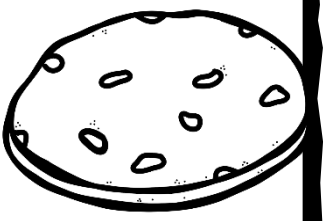

I have 24 biscuits to put into 3 bags. I have to share them equally. How many biscuits will be in each bag?

Phonics:

Read and write the following list of phonics words:

-aw-	Write it:	-ie-	Write it:
paw	_____	tie	_____
claw	_____	die	_____
law	_____	replied	_____
draw	_____	cried	_____
yawn	_____	pie	_____
flaw	_____	lie	_____
jaw	_____	fried	_____
crawl	_____	tried	_____
dawn	_____		
straw	_____		

Phonics sentences:

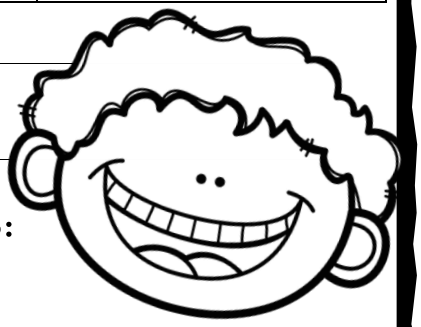

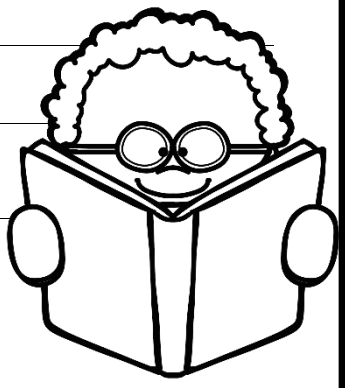

Write sentences using the following words:

1. cried, paw

2. tried, straw

3. lie, law

_____

_____

4. jaw, yawn

_____

_____

Alphabetical order:

Put the words in alphabetical order:

strawberry, orange, apple, watermelon, pear, banana

_____

_____

_____

Plurals:

A plural is a word that shows that there is more than one person, animal, place or thing. If the word ends in a vowel + o then add -s. If it ends in a consonant + o then add -es.

Example: 1 zoo → 2 zoos

1 hero → 2 heroes

1 radio → 2 _____ 1 echo → 2 _____

1 stereo → 2 _____ 1 tomato → 2 _____

1 video → 2 _____ 1 potato → 2 _____

Homophones:

Homophones are words that sounds the same but are spelt differently and mean different things.

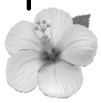 flower – flour 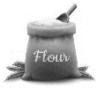

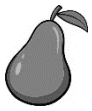 pear – pair 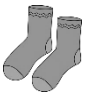

Write a sentence for each of these homophones:

flower → _____

_____

flour → _____

_____

Prepositions:

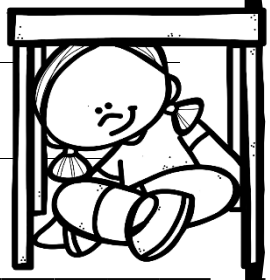

Prepositions are words that tell you where something is. They are words like:

in, out, under, above, below, in front, behind, next to.

Can you think of more? _____

Handwriting:

Copy the following letters:

Q q

R r

S s

Calculate:

1. 432 + 125 = _____

2.

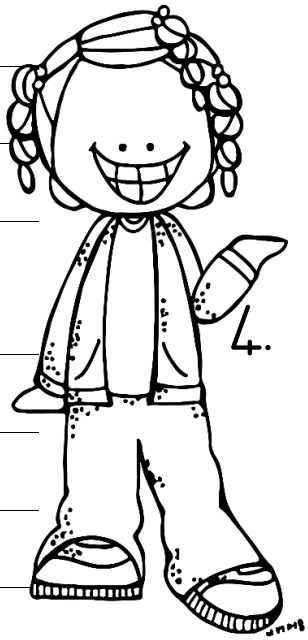

293 - 241 = _____

3. 263 + 216 = _____

4. 275 - 142 = _____

5. 352 + 134 = _____

6. 368 - 253 = _____

Place value:

347 → _____

325 → _____

562 → _____

426 → _____

Value:

528 → _____

456 → _____

175 → _____

231 → _____

2 More: _____

349 → _____ 235 → _____

182 → _____ 451 → _____

Measurement: _____

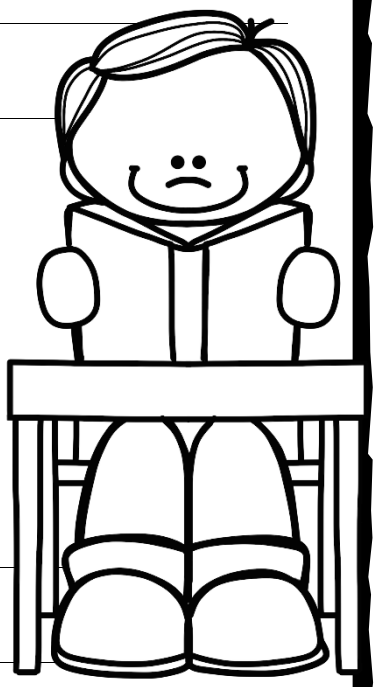

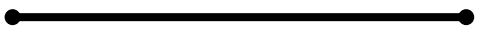 = _____ cm

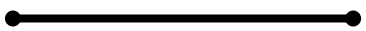 = _____ cm

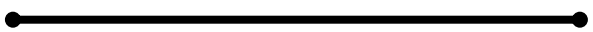 = _____ cm

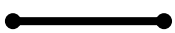 = _____ cm

Money: _____

R6 + R5 + R2 + 10c + 50c = _____

R10 - R5 - R2 - R2 - 20c = _____

Word sum: _____

Mom loves baking cakes. She starts baking at 2 o'clock and finishes at half past 3. How long did it take her to bake the cake?

Klanke:

Lees en skryf die volgende woorde:

	Woord:	Skryf:	Engels:
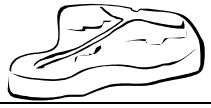	vleis	_____	meat
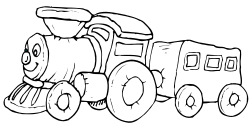	trein	_____	train
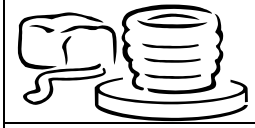	klei	_____	clay
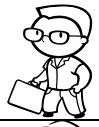	reis	_____	travel
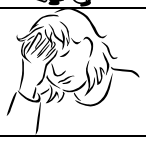	eina	_____	ouch
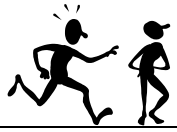	weier	_____	refuse
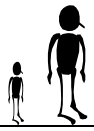	klein	_____	small
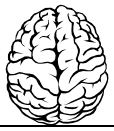	brein	_____	brain

Klankesinne:

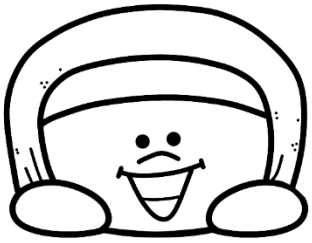

Skryf sinne met die volgende woorde:

1. eina

2. klein

Voorsetsels:

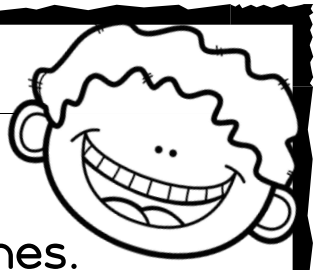

Voorsetsels are prepositions.

Write the Afrikaans words under the English ones.

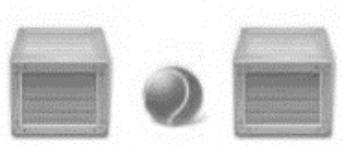	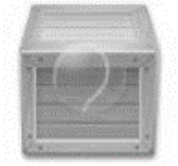	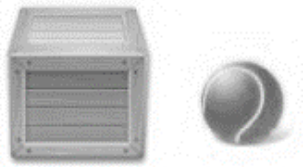
between _____	inside _____	next to _____
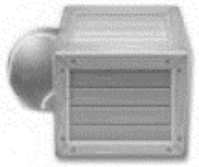	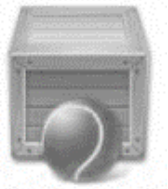	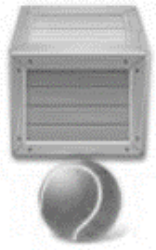
behind _____	in front _____	under _____
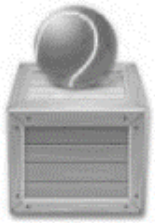	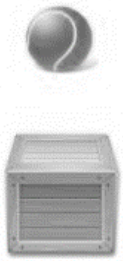	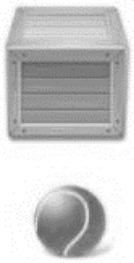
on _____	above _____	below _____

langs	tussen	voor	op	onder
bokant	agter	onderkant	in	

Match the picture to the Afrikaans word.

Insekte

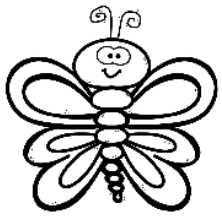		sprinkaan
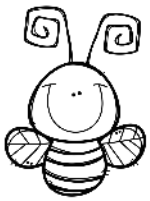		mier
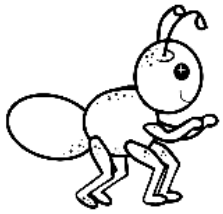		by
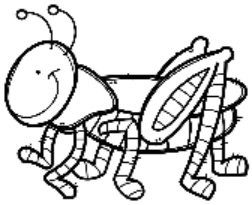		skoenlapper

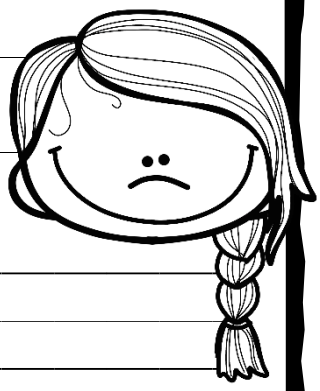

Handwriting:

Copy the following letters:

T t

U u

V v

W w

Double:

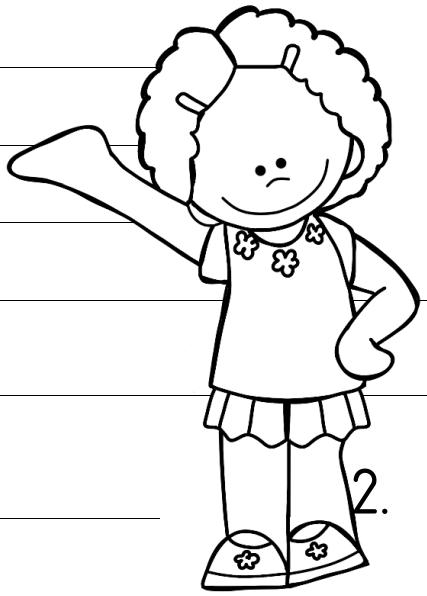

1. 174 → _____

2. 263 → _____

3. 325 → _____

4. 187 → _____

Halve:

1. 652 → _____

2. 276 → _____

3. 438 → _____

4. 194 → _____

Break up:

196 = _____ + _____ + _____

475 = _____ + _____ + _____

358 = _____ + _____ + _____

264 = _____ + _____ + _____

Small to big:

95, 63, 78, 54, 127, 5.

_____, _____, _____, _____, _____, _____.

423, 234, 324, 432, 243, 342.

_____, _____, _____, _____, _____, _____.

Fractions:

Colour the fractions correctly:

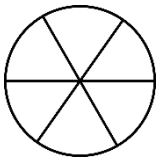	$\frac{4}{6}$	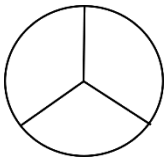	$\frac{2}{3}$
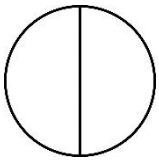	$\frac{1}{2}$	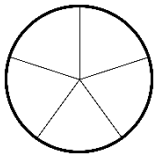	$\frac{4}{5}$
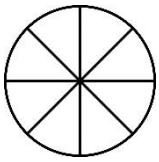	$\frac{5}{8}$	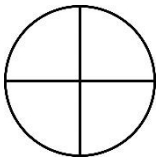	$\frac{3}{4}$

Word sum:

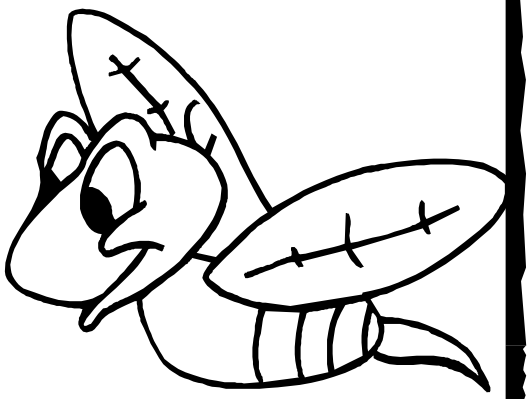

There are 264 bees in a bee hive. If half of them leave the hive, how many will be left?

Graph:

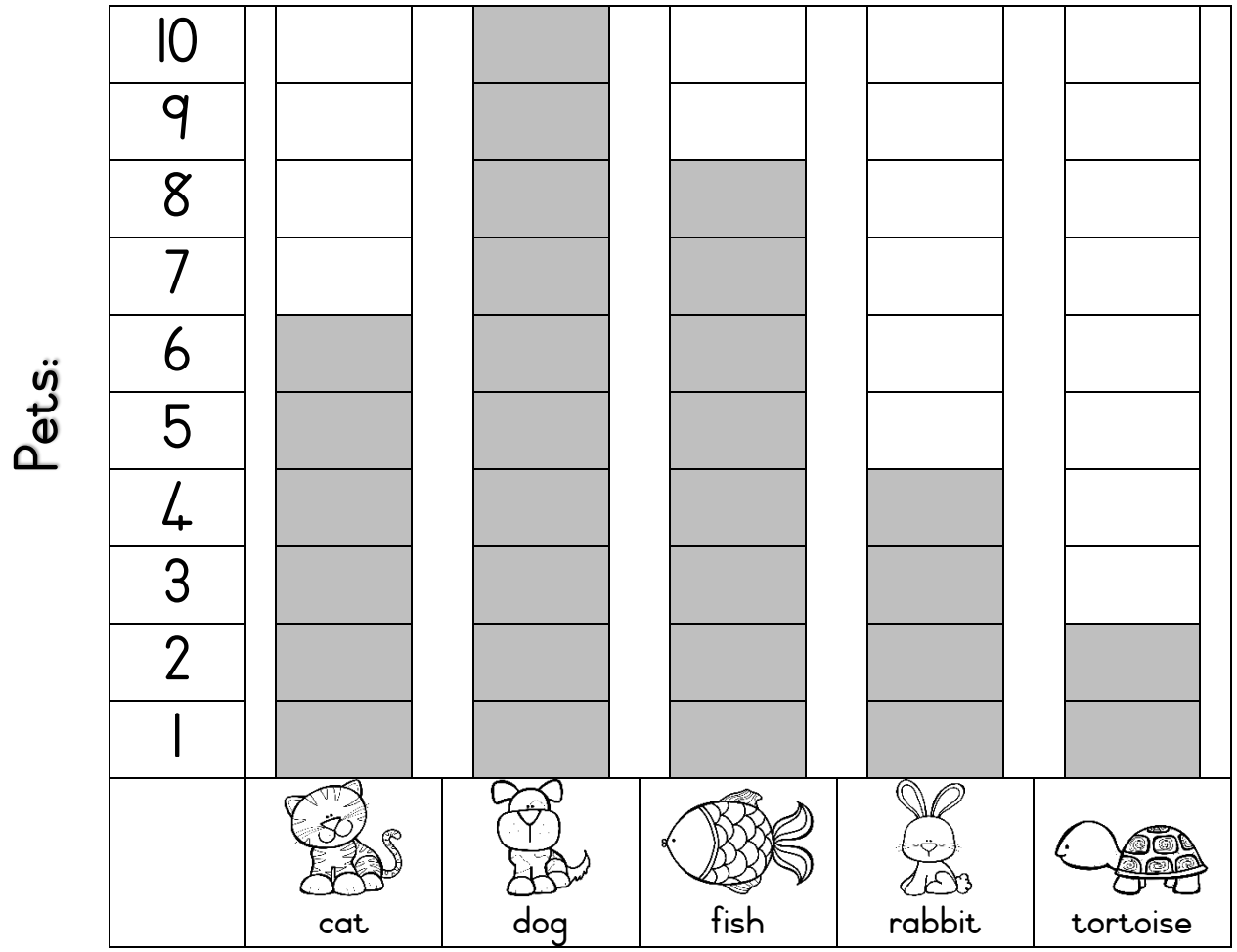

Look at the graph and answer the following questions:

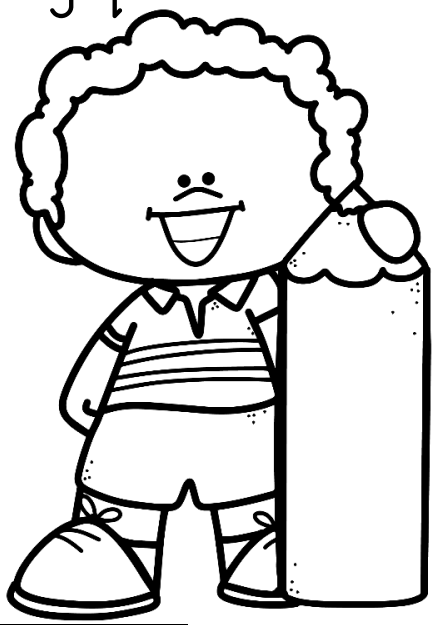

1. How many people have dogs?

_____

2. Which pet is the most popular?

_____

3. How many pets have 4 legs?

_____

4. Which pets don't have fur?

_____

5. How many pets are shown on this graph altogether?

_____

Phonics:

Read and write the following list of phonics words:

-ie-	Write it:	-igh	Write it:
cries	_____	high	_____
dries	_____	sigh	_____
fries	_____	thigh	_____
spies	_____	flight	_____
tries	_____	night	_____
cried	_____	light	_____
dried	_____		
fried	_____		
spied	_____		
tried	_____		

Phonics sentences:

Write sentences using the following words:

1. cries, night

2. spied, high

3. tries, light

4. tried, flight

Nouns:

Nouns are naming words. You can see, touch and feel them.

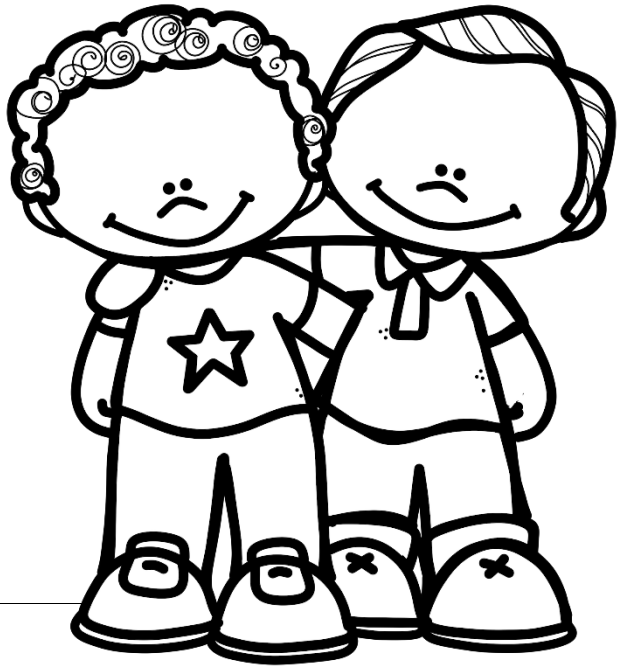

Circle the nouns:

1. My desk is neat.
2. This banana is delicious.
3. That puppy is so fluffy.
4. I love eating vegetables.

Verbs:

Verbs are doing words. They are actions that you can do.

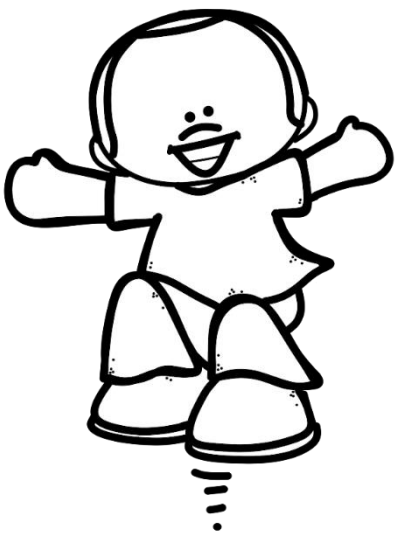

Circle the verbs:

1. I ran in the race.
2. My grandfather sleeps a lot.
3. I make my own lunch.
4. Eating healthy foods is good.

Plurals:

A plural is a word that shows that there is more than one person, animal, place or thing. If the word ends in a vowel + y then add -s. If it ends in a consonant + y then the -y changes to -ies.

Example: 1 day → 2 days

1 city → 2 cities

1 key → 2 _____ 1 baby → 2 _____

1 boy → 2 _____ 1 story → 2 _____

1 guy → 2 _____ 1 party → 2 _____

Prepositions:

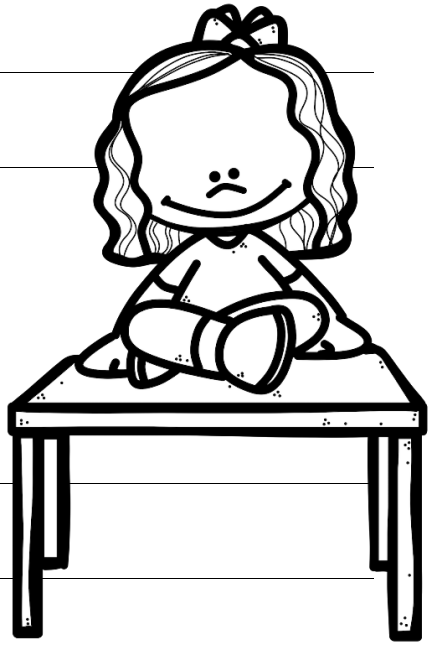

Circle the prepositions:

1. The pencil is on the desk.
2. She stands behind him.

Handwriting:

Copy the following letters:

X x

Y y

Z z

Story time:

Read the following story and then write your own ending.

The bug hunt

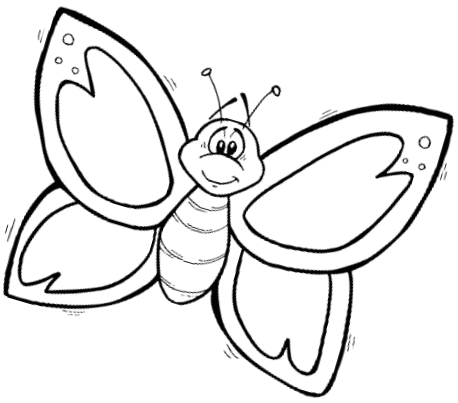

I went on a bug hunt this morning. The sun was shining and I could hear birds singing. I walked through the garden and saw a few butterflies and bees.

I had to get down on my hands and knees to see if I could find the tiny creepy crawlies. I pulled the blades of grass aside and saw some ants. They were very busy and moving very quickly. I wondered where they were going and why they were in such a hurry...

Counting:

365, 375, 385, _____, _____, _____, _____, _____.
280, 278, 276, _____, _____, _____, _____, _____.
300, 297, 294, _____, _____, _____, _____, _____.
128, 124, 120, _____, _____, _____, _____, _____.
575, 570, 565, _____, _____, _____, _____, _____.
850, 800, 750, _____, _____, _____, _____, _____.

Times tables:

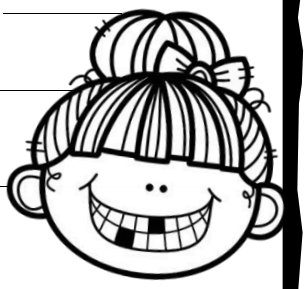

2 × 3 = _____	3 × 5 = _____	4 × 2 = _____
5 × 4 = _____	4 × 3 = _____	6 × 5 = _____
3 × 2 = _____	6 × 4 = _____	5 × 3 = _____
4 × 5 = _____	5 × 2 = _____	3 × 4 = _____

10 Less:

145 → _____ 278 → _____
362 → _____ 183 → _____

Divide:

Yummy, yummy. The answer is in my tummy.

1. 28 ÷ 4 = _____

○ ○ ○ ○

2. 27 ÷ 3 = _____

○ ○ ○

Time:

Match the digital clocks to the time in words.

Digital clock:	Time in words:
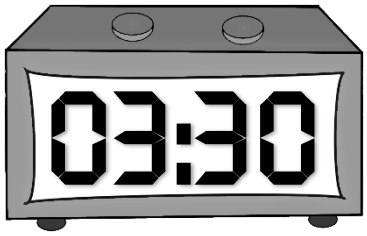	12 o'clock
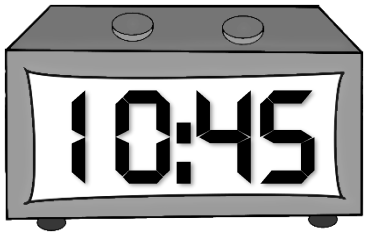	Quarter past 9
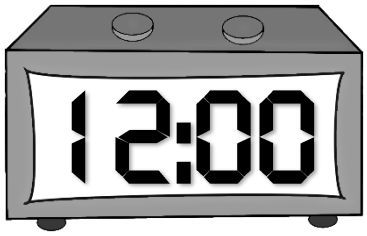	Half past 3
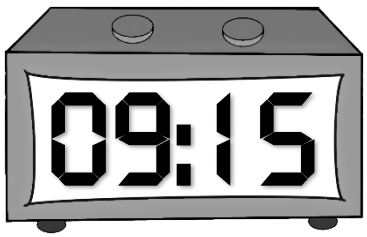	Quarter to 11

Word sum:

I have 254 stickers and my friend has 233. How many stickers do we have altogether?

Patterns:

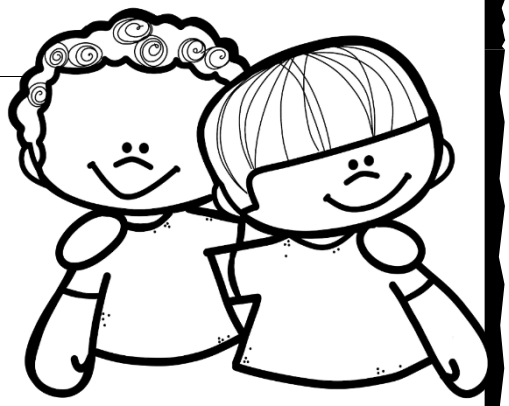

Complete the following patterns:

☾, ●, ☽, _____, _____, _____.

▲, ▼, ▲, ▼, _____, _____, _____, _____.

Quick sums:

Do these sums as quickly as you can:

1. 26 + 3 = _____
2. 15 + 10 = _____
3. 8 + 12 = _____
4. 7 + 9 = _____
5. 13 + 15 = _____
6. 15 - 6 = _____
7. 28 - 13 = _____
8. 13 - 7 = _____
9. 25 - 22 = _____
10. 14 - 11 = _____

1. 20 + 40 = _____
2. 30 + 50 = _____
3. 60 + 30 = _____
4. 50 + 20 = _____
5. 90 + 10 = _____
6. 80 - 40 = _____
7. 60 - 30 = _____
8. 90 - 20 = _____
9. 30 - 10 = _____
10. 50 - 40 = _____

Klanke:

Lees en skryf die volgende woorde:

	Woord:	Skryf:	Engels:
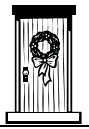	deur	_____	door
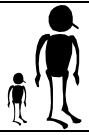	reus	_____	giant
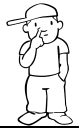	neus	_____	nose
Dit is my beurt.	beurt	_____	turn
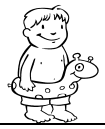	seun	_____	boy
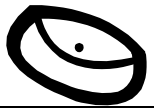	beursie	_____	purse
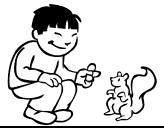	neut	_____	nut
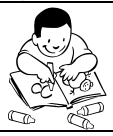	kleur	_____	colour

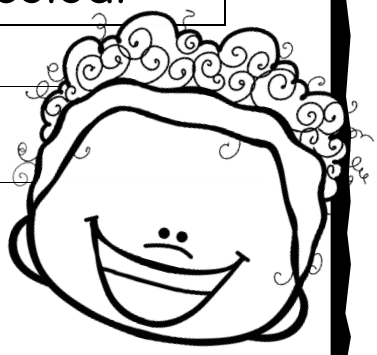

Klankesinne:

Skryf sinne met die volgende woorde:

1. deur

2. seun

Voorsetsels:

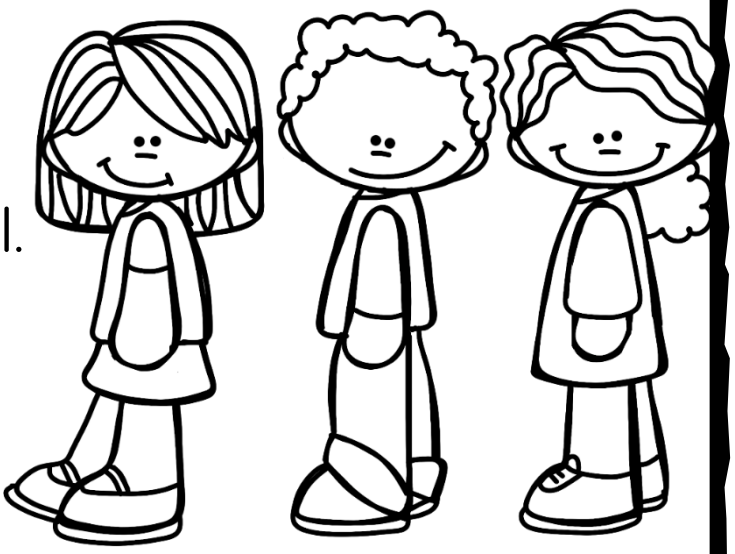

Circle the voorsetsels:

1. Die hond is op die mat.
2. Ek loop agter my ma.
3. My bene is onder die tafel.
4. My vriend sit langs my.

Skryf jou eie sinne:

voor

tussen

Handwriting:

Write 1 line of each of the following words (in cursive):

cat, boy, sit, bus

Use the Shapes and Objects pictures at the back of the book to cut, sort, paste and colour.

2-D Shapes		3-D Objects	

Divide:

1. 21 ÷ 3 = _____

2. 36 ÷ 3 = _____

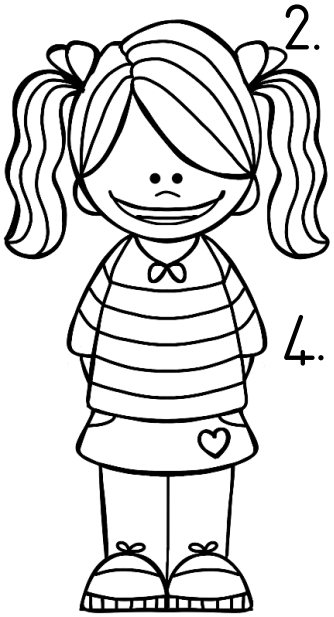

3. 16 ÷ 4 = _____

4. 24 ÷ 4 = _____

5. 35 ÷ 5 = _____

6. 55 ÷ 5 = _____

Number names:

249 → _____

187 → _____

386 → _____

192 → _____

Odd or even:

268 → _____

293 → _____

347 → _____

159 → _____

Round off:

362 → _____ 289 → _____

147 → _____ 351 → _____

Objects:

Match the object to the faces it has:

Object:	Faces:
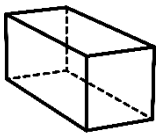	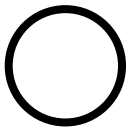
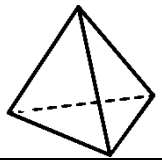	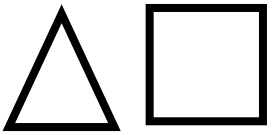
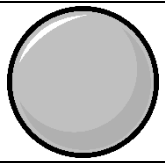	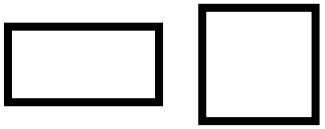
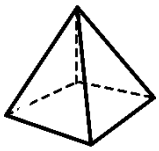	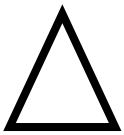

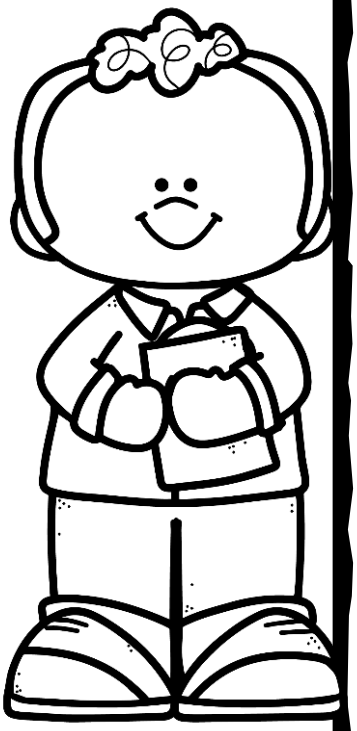

Word sum:

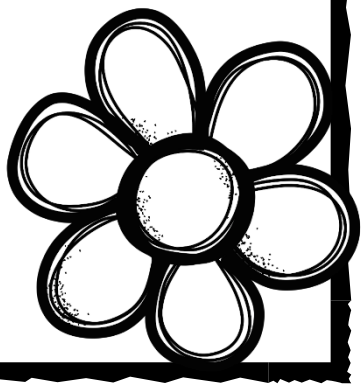

Our garden has 8 rows of flowers. There are 5 flowers in each row. How many flowers are in the garden altogether?

Phonics:

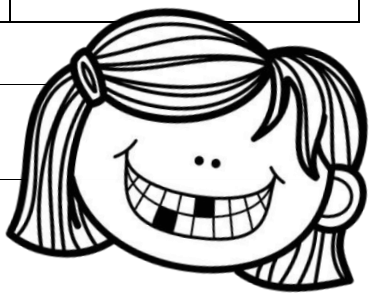

Read and write the following list of phonics words:

-ew	Write it:	-ue-	Write it:
stew	_____	Tuesday	_____
few	_____	due	_____
pew	_____	barbeque	_____
threw	_____	avenue	_____
new	_____	clue	_____
dew	_____	rescue	_____
blew	_____	blue	_____
crew	_____	cruel	_____
chew	_____		
drew	_____		

Phonics sentences:

Write sentences using the following words:

1. stew, Tuesday

2. new, blue

3. chew, barbeque

4. threw, rescue

Nouns:

List 4 of your own:

1. _____ 2. _____
3. _____ 4. _____

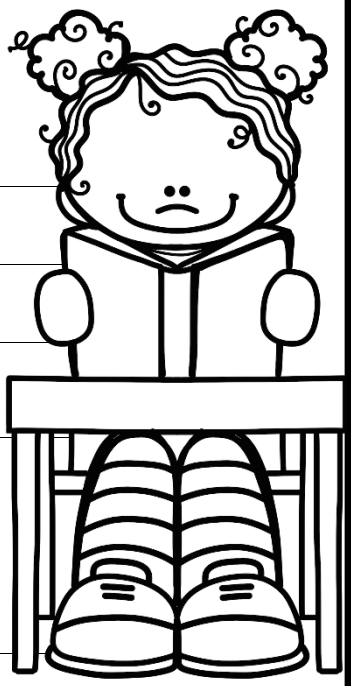

Proper Nouns:

List 4 of your own:

1. _____ 2. _____
3. _____ 4. _____

Verbs:

List 4 of your own:

1. _____ 2. _____
3. _____ 4. _____

Plurals:

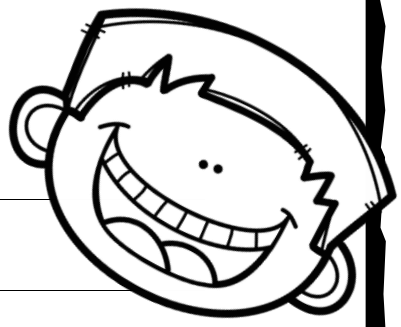

If the word ends in f or fe, change the f or fe to -ves.

Example: 1 leaf → 2 leaves

1 life → 2 lives

1 wolf → 2 _____ 1 knife → 2 _____

1 scarf → 2 _____ 1 wife → 2 _____

Prepositions:

Use these prepositions in sentences:

over _____

next to _____

Handwriting:

Write 1 line of each of the following words (in cursive):

rat, top, pig, hug

Calculate:

1. 352 + 127 = _____

2.

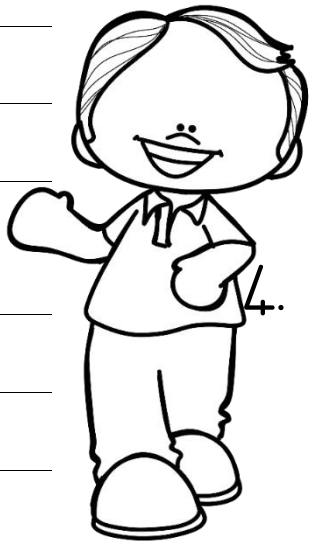

536 - 324 = _____

3. 261 + 235 = _____

4. 384 - 283 = _____

5. 436 + 132 = _____

6. 479 - 357 = _____

Place value:

463 → _____

257 → _____

356 → _____

139 → _____

Value:

485 → _____

253 → _____

328 → _____

165 → _____

4 More:

258 → _____ 461 → _____

362 → _____ 246 → _____

Measurement:

1000 g = 1 kg

2000 g = _____kg 3 kg = _____g

500 g = _____kg 5 kg = _____g

Money:

Change from rands to cents and cents to rands.

R 4,00 = 400c 300c = R 3,00

R 5,50 = _____c 620c = R_____

R 8,20 = _____c 260c = R_____

Word sum:

I have 84 marbles to put into 4 bags. There has to be an equal amount in each bag. How many marbles will be in each bag?

Klanke:

Lees en skryf die volgende woorde:

	Woord:	Skryf:	Engels:
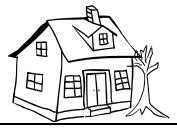	huis	_____	house
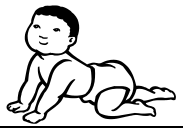	kruip	_____	crawl
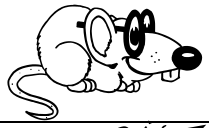	muis	_____	mouse
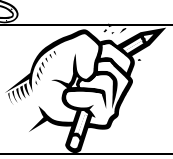	vuis	_____	fist
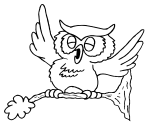	uil	_____	owl
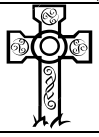	kruis	_____	cross
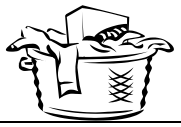	vuil	_____	dirty
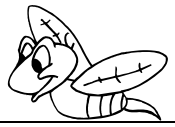	suis	_____	buzz

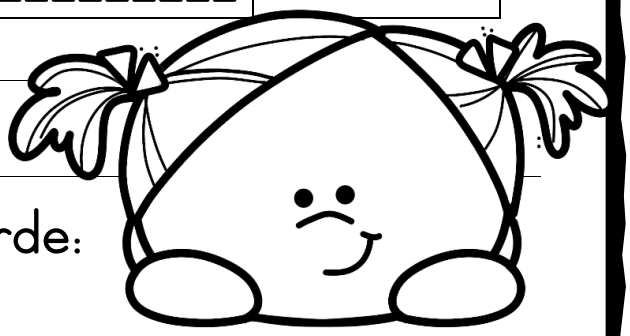

Klankesinne:

Skryf sinne met die volgende woorde:

1. muis

2. huis

Verlede tyd:

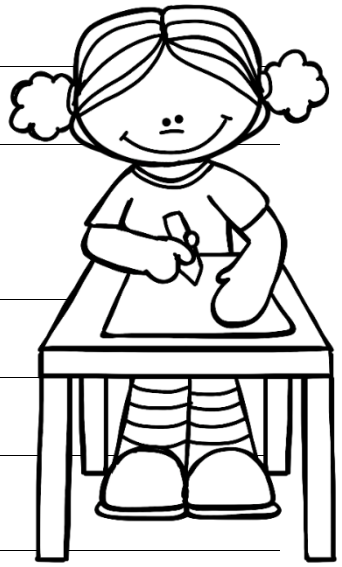

1. My ouma sit.

2. Die vrou loop.

3. Die baba huil.

4. Die bakker bak brood.

Handwriting:

Write 1 line of each of the following words (in cursive):

fan, pot, fit, mud

Double:

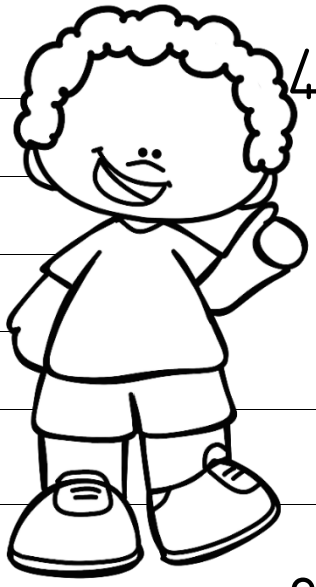

1. 256 → _____

2. 184 → _____

3. 162 → _____

4. 324 → _____

Halve:

1. 346 → _____

2. 182 → _____

3. 256 → _____

4. 564 → _____

Break up:

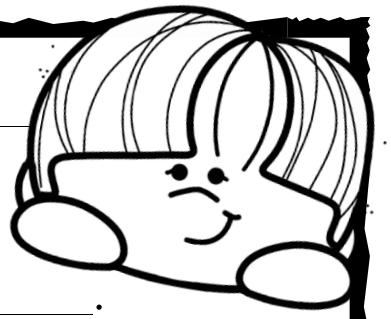

234 = _____ + _____ + _____

356 = _____ + _____ + _____

176 = _____ + _____ + _____

482 = _____ + _____ + _____

Big to small:

85, 32, 76, 13, 69, 92.

_____, _____, _____, _____, _____, _____.

154, 541, 415, 145, 514, 451.

_____, _____, _____, _____, _____, _____.

Fractions:

Write the correct fractions:

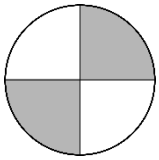	—	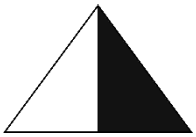	—
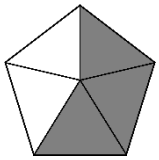	—	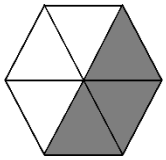	—
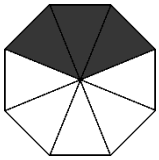	—	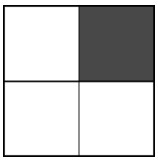	—

Word sum:

If I go to bed at 8 o'clock and I wake up at 6 o'clock. How long will I have slept for?

Graph: _____

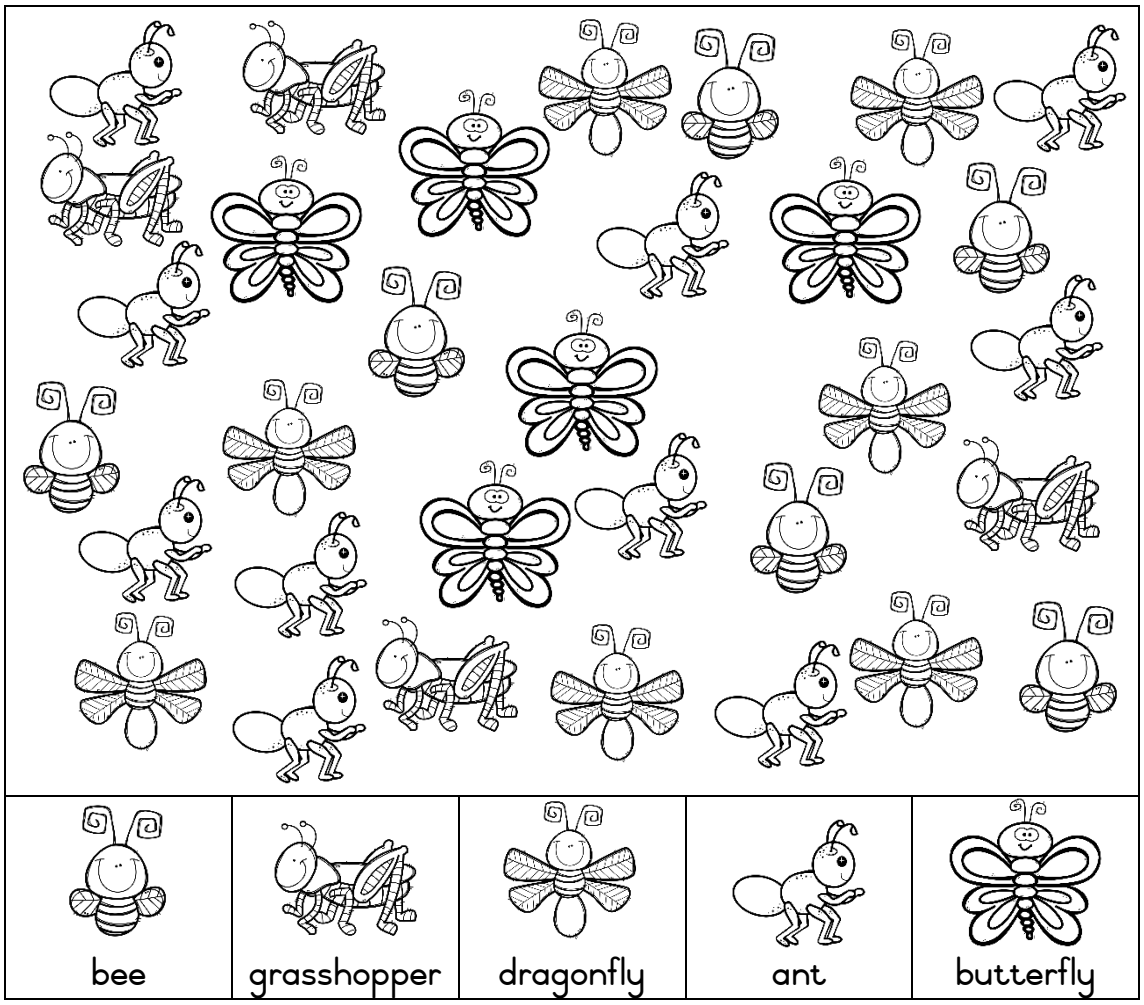

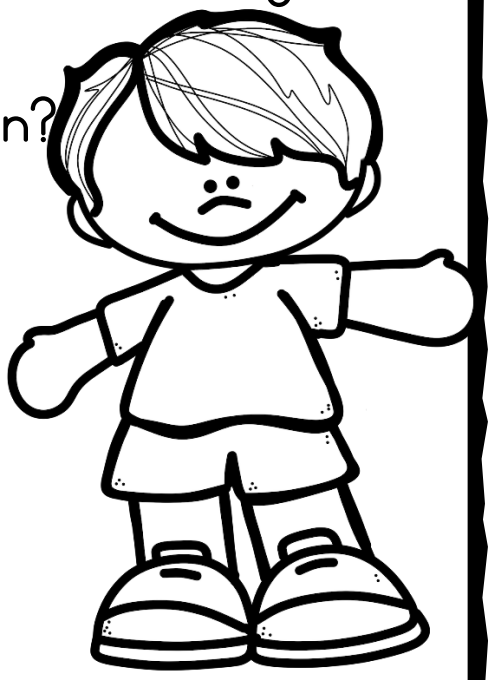

Look at the scatter graph and answer the following questions:

1. How many types of insects are shown?

   _____

2. Which insect is there the most of?

   _____

3. How many butterflies are there?

   _____

4. How many bees are there?

   _____

5. How many insects are in the block altogether?

   _____

Phonics:

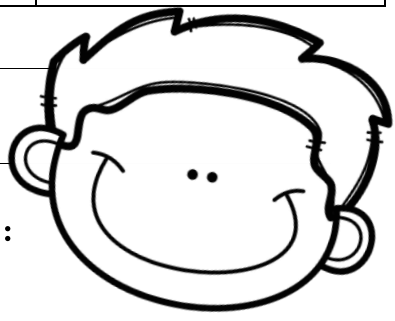

Read and write the following list of phonics words:

-ph-	Write it:	-gh	Write it:
telephone	_____	laugh	_____
elephant	_____	enough	_____
alphabet	_____	tough	_____
photograph	_____	cough	_____
orphan	_____	rough	_____
dolphin	_____		
phonics	_____		
homophone	_____		

Phonics sentences:

Write sentences using the following words:

1. telephone. laugh

2. elephant, tough

3. enough, phonics

4. rough, dolphin

Adjectives:

Adjectives are words that tell you more about a noun. They describe the noun.

Example: The red apple is in the tree.
Red tells you more about the apple.

Circle the adjectives:

1. The butterfly is on the big flower.
2. My neighbour is an old man.

Adverbs:

Adverbs are words that tell you more about a verb. They say how, when or where something happens.

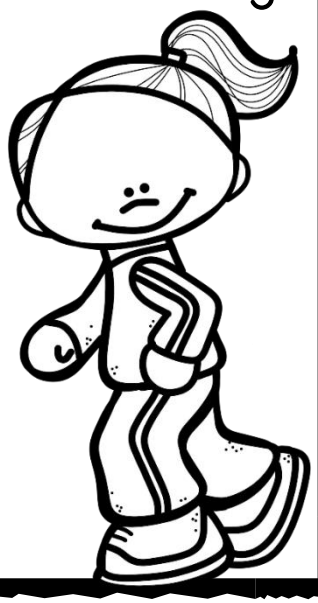

Example: He walked slowly.
How did he walk? Slowly.

Circle the adverbs:

1. He ran to the shop quickly.
2. I worked neatly.

Plurals:

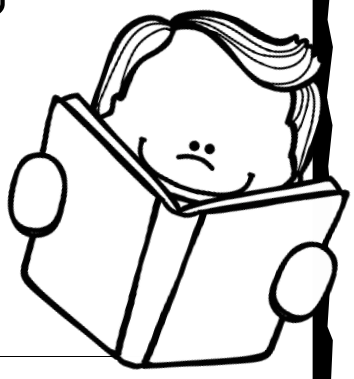

Plurals are words that show more than 1 thing. Some plurals change completely.

Can you complete these?

1 man →	2 _____	1 foot →	2 _____
1 child →	2 _____	1 tooth →	2 _____
1 mouse →	2 _____	1 sheep →	2 _____
1 person →	2 _____	1 fish →	2 _____

Handwriting:

Write 1 line of each of the following words (in cursive):

pan, son, tip, fun

Story Time:

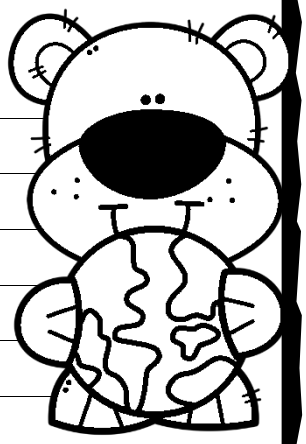

If you could change one thing in the world, what would it be and why?

Counting:

532, 534, 536, _____, _____, _____, _____, _____.
369, 366, 363, _____, _____, _____, _____, _____.
465, 470, 475, _____, _____, _____, _____, _____.
625, 615, 605, _____, _____, _____, _____, _____.
455, 505, 555, _____, _____, _____, _____, _____.
204, 208, 212, _____, _____, _____, _____, _____.

Times tables:

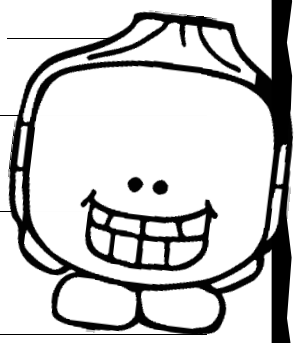

7 × 2 = _____	9 × 2 = _____	5 × 2 = _____
4 × 3 = _____	8 × 3 = _____	2 × 3 = _____
5 × 4 = _____	3 × 4 = _____	7 × 4 = _____
3 × 5 = _____	5 × 5 = _____	10 × 5 = _____

5 Less:

210 → _____ 369 → _____
427 → _____ 142 → _____

Divide:

1. 48 ÷ 4 = _____

○ ○ ○ ○

2. 63 ÷ 3 = _____

○ ○ ○

Time:

Write the time in words for each of the clocks.

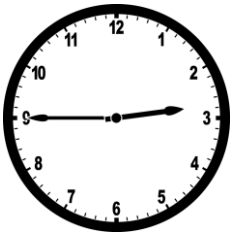	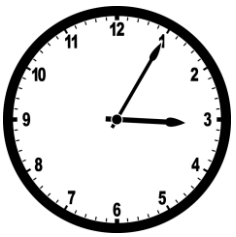	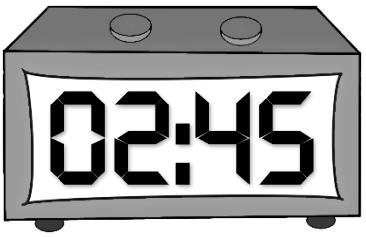
_____	_____	_____
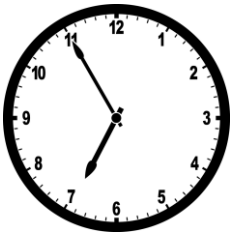	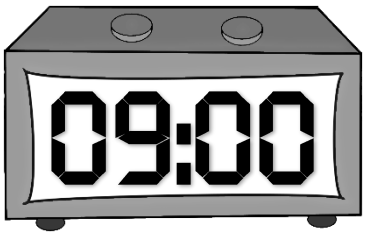	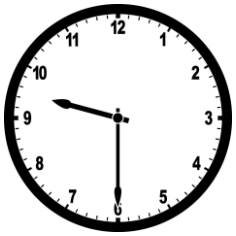
_____	_____	_____
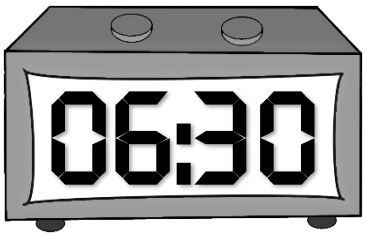	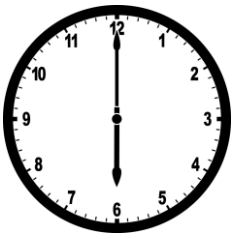	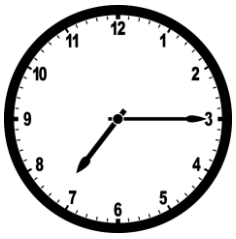
_____	_____	_____

Word sum:

My brother has 65 toys and I have 52 toys. How many more toys does my brother have compared to me?

Patterns:

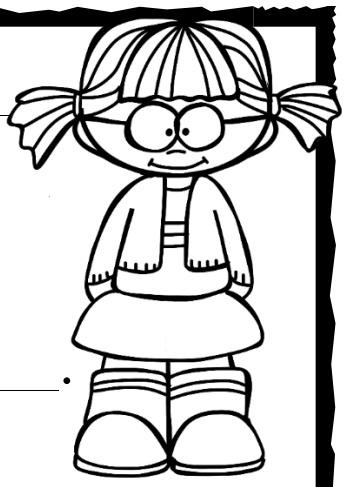

Complete the following patterns:

★, ●, ☽, ✓, _____, _____, _____, _____.

↑, ↘, ↓, ↖, _____, _____, _____, _____.

Quick sums:

Do these sums as quickly as you can:

1. 15 + 13 = _____
2. 24 + 9 = _____
3. 17 + 21 = _____
4. 15 + 12 = _____
5. 22 + 18 = _____
6. 24 - 12 = _____
7. 17 - 8 = _____
8. 26 - 13 = _____
9. 13 - 5 = _____
10. 28 - 11 = _____

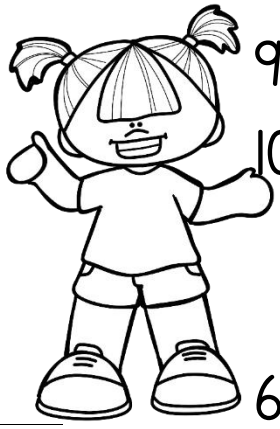

1. 30 + 50 = _____
2. 40 + 60 = _____
3. 70 + 10 = _____
4. 60 + 30 = _____
5. 10 + 80 = _____
6. 90 - 50 = _____
7. 70 - 40 = _____
8. 100 - 30 = _____
9. 40 - 20 = _____
10. 60 - 50 = _____

Klanke:

Lees en skryf die volgende woorde:

	Woord:	Skryf:	Engels:
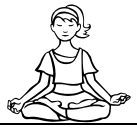	vrou	_____	woman
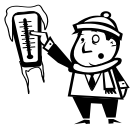	koud	_____	cold
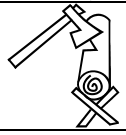	hout	_____	wood
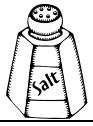	sout	_____	salt
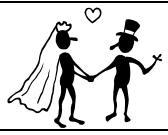	trou	_____	marry
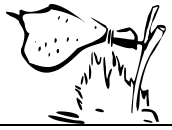	boud	_____	buttocks or leg of meat
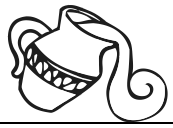	lou	_____	lukewarm
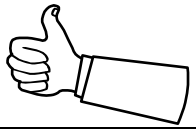	mou	_____	sleeve

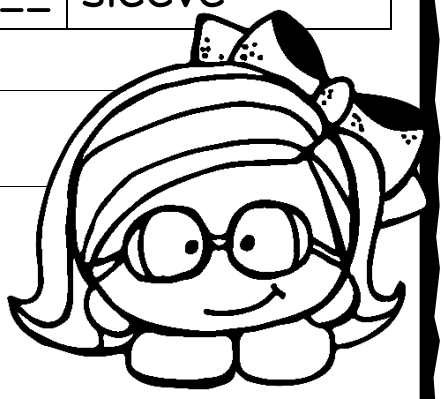

Klankesinne:

Skryf sinne met die volgende woorde:

1. vrou

_____

_____

2. hout

_____

_____

Negetiewe vorm:

We use negative form by using the words "nie".

Example: I am writing. → I am not writing.

Ek skryf. → Ek skryf nie.

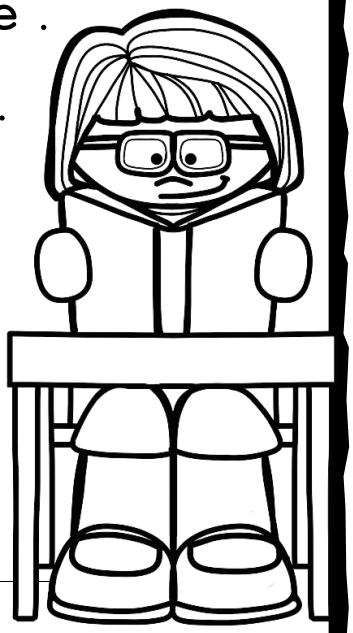

1. Pappa lees 'n boek.
   Pappa lees nie 'n boek nie.
2. Die hond blaf.

   _____
3. Die boom is groot.

   _____

   _____

_____

Handwriting:

Write the following sentences (in cursive):

Insects have six legs. Some insects have wings. All insects have 3 body parts.

_____

_____

_____

_____

_____

_____

_____

_____

_____

_____

_____

_____

My garden:

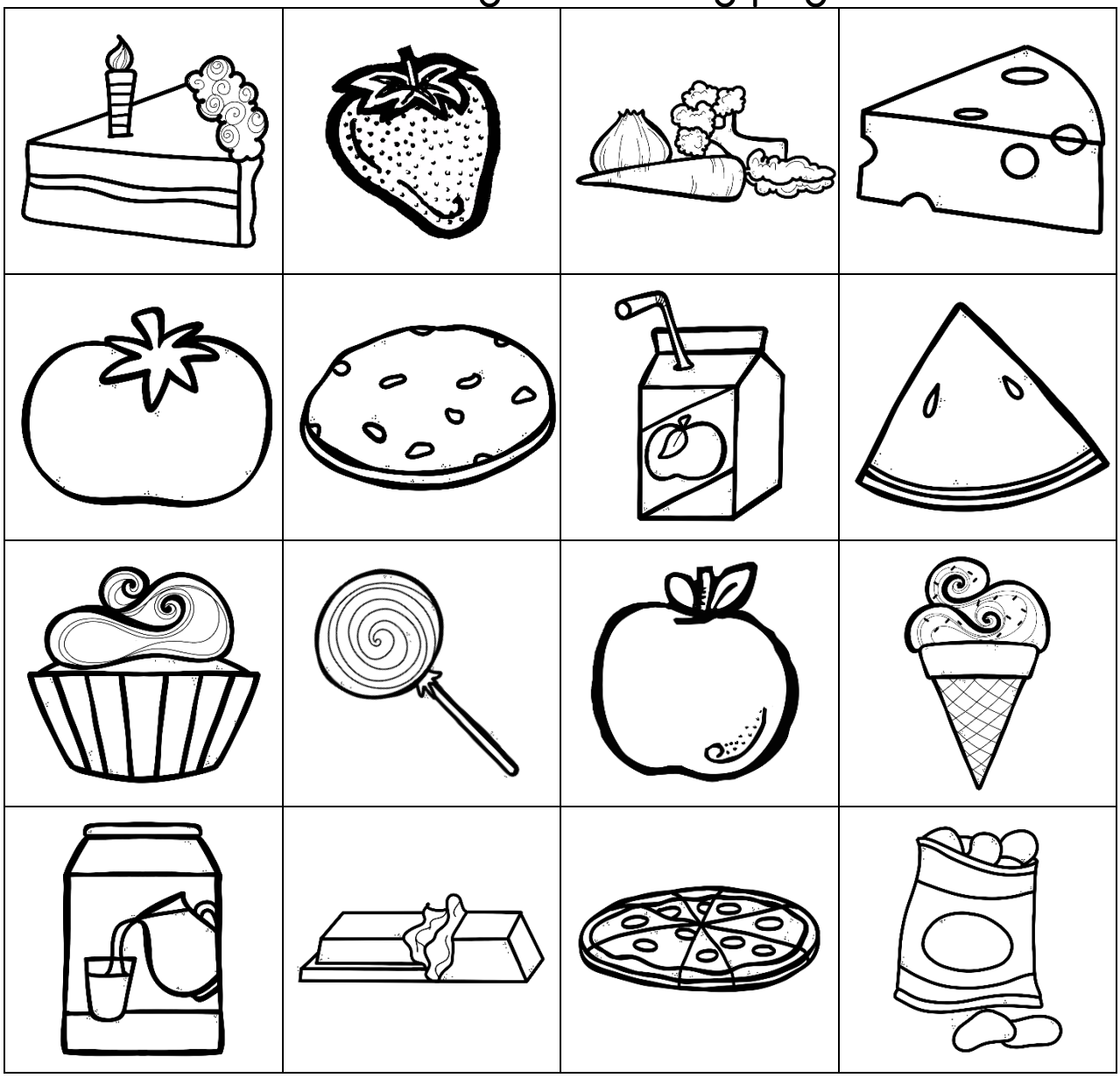

Healthy or unhealthy:

Cut these pictures out and paste them in the correct columns on the Healthy/Unhealthy page.

2-D Shapes or 3-D Objects:

Cut these pictures out and paste them in the correct columns on the Shapes/Objects page.

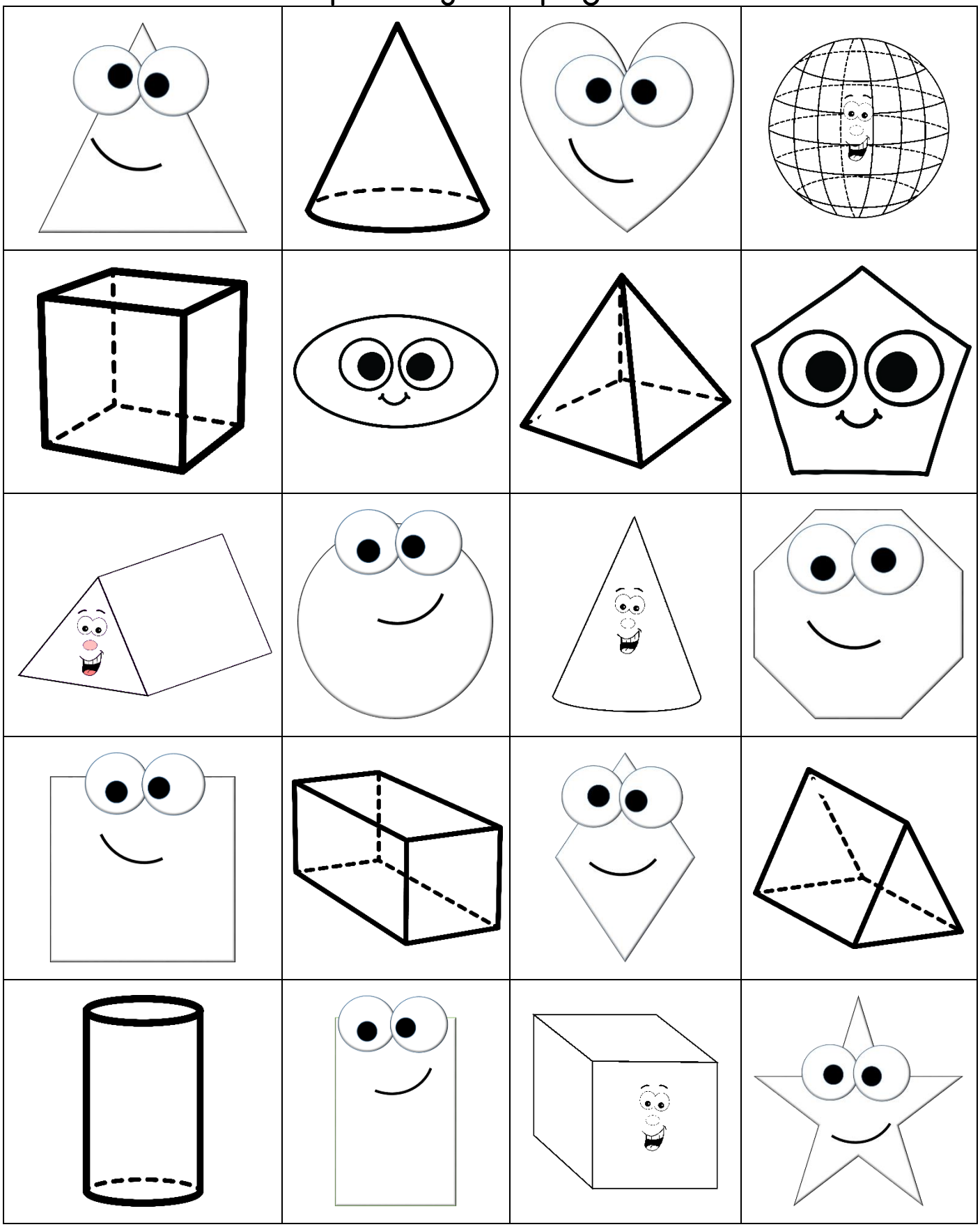

Use these pictures to create your own garden.

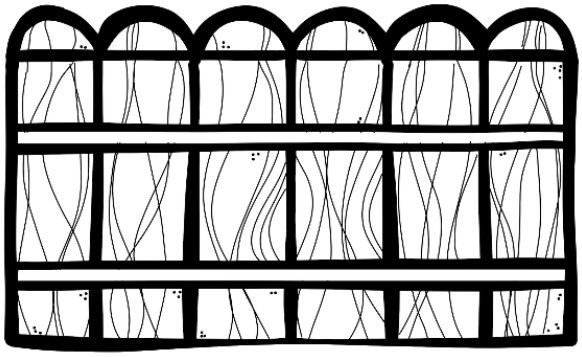

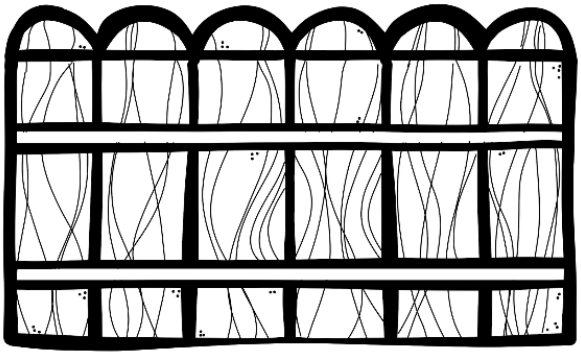

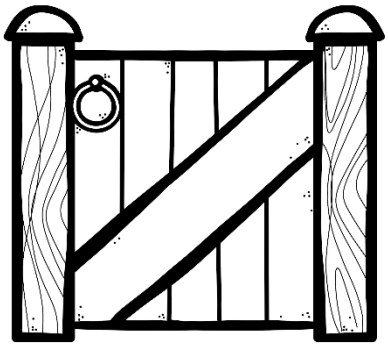

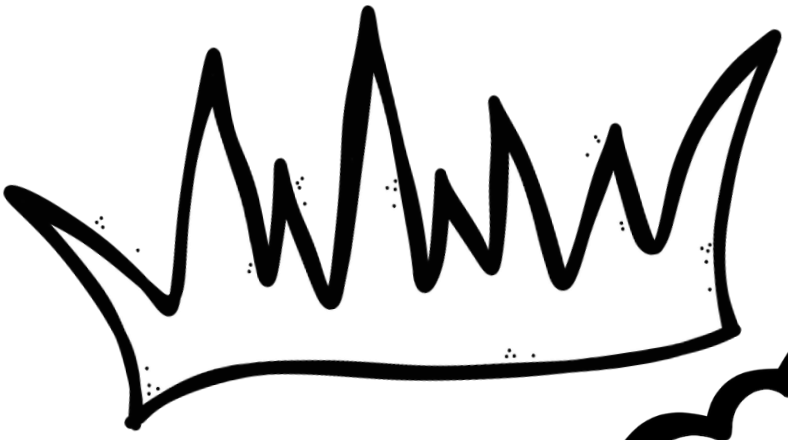

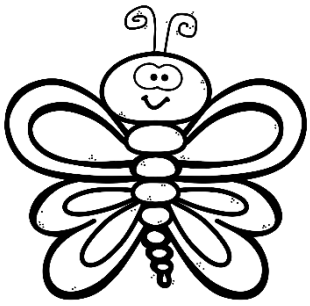

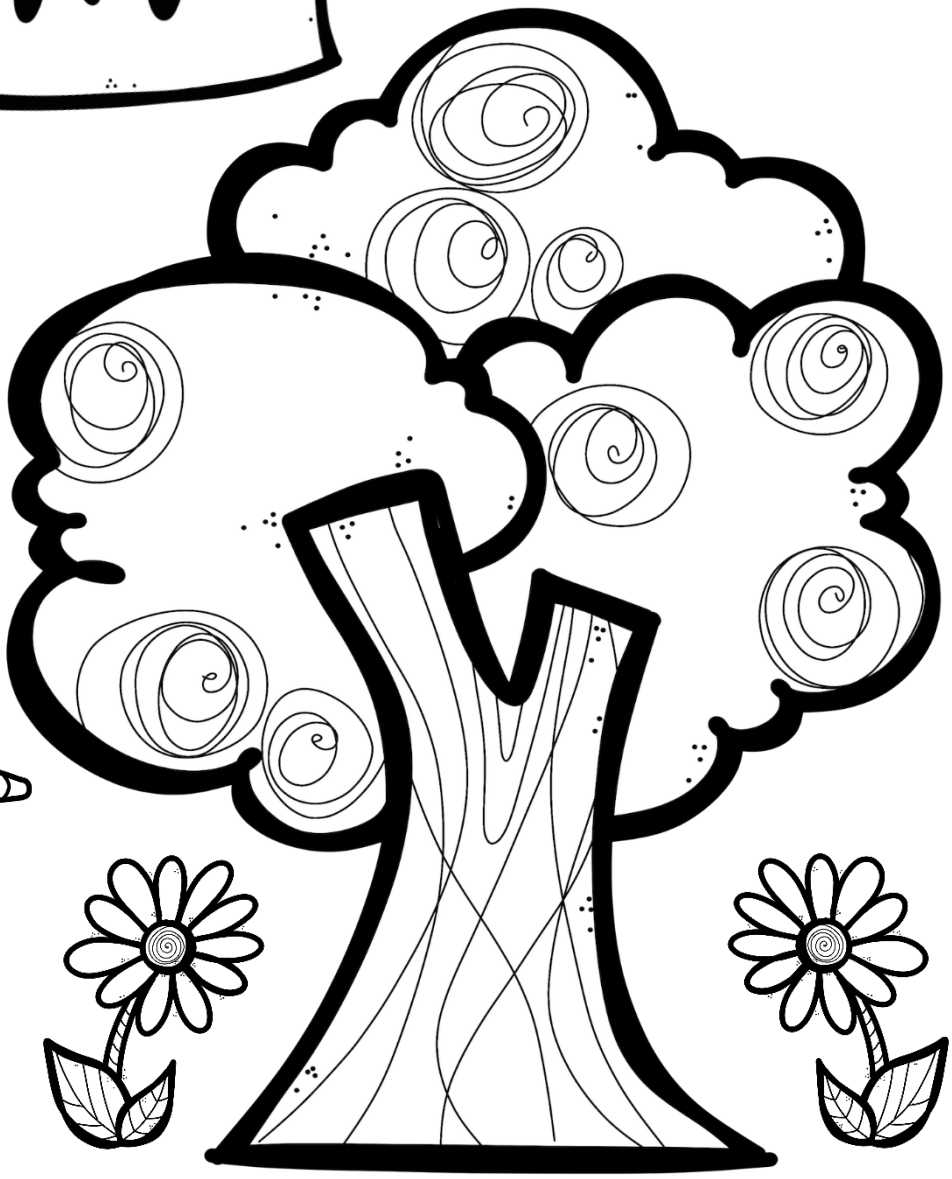

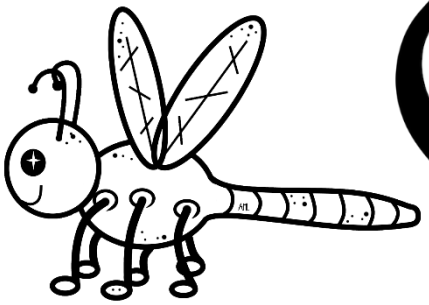

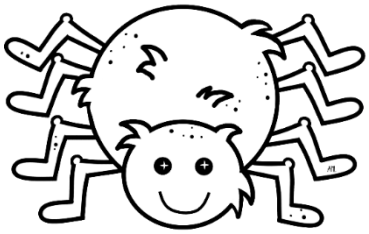

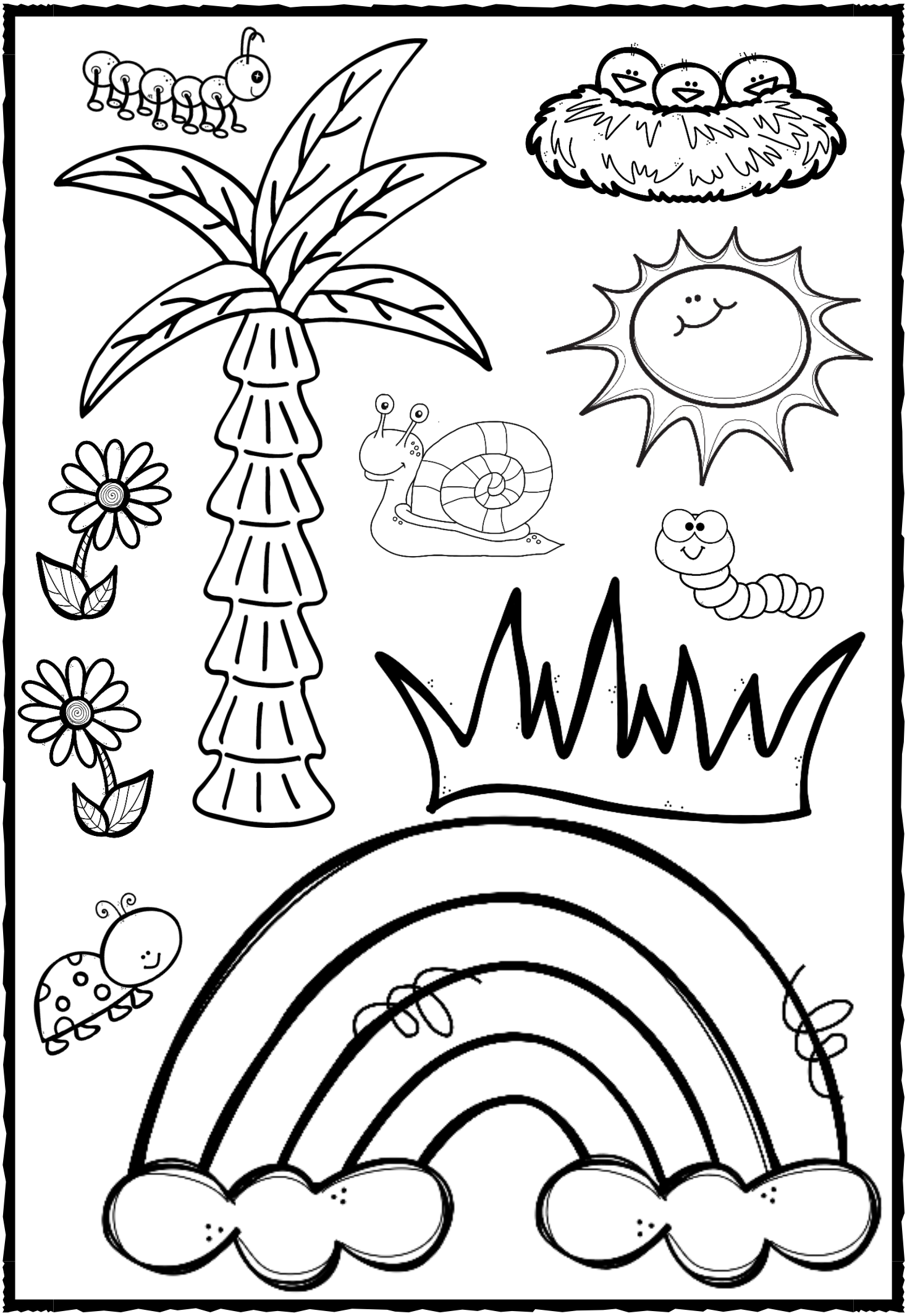