Surface Area

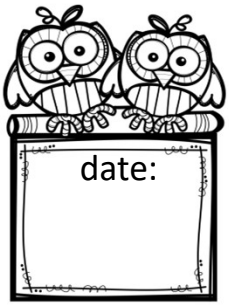

I can find the surface area of three dimensional figures using nets.

Directions: Find the surface area of each figure.
Figures are not drawn to scale.

1)

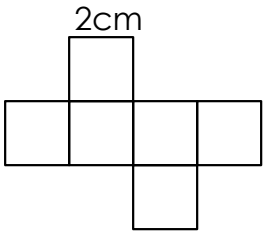

2)

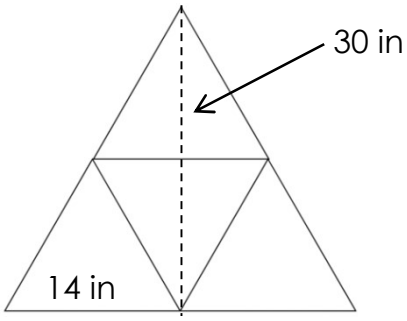

3)

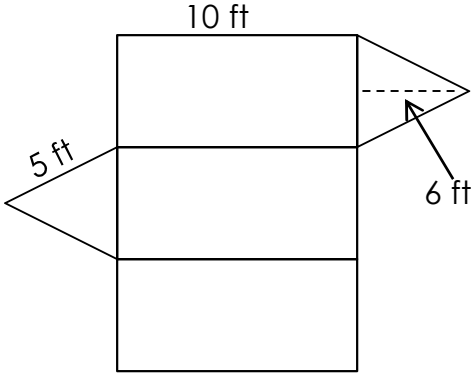

4)

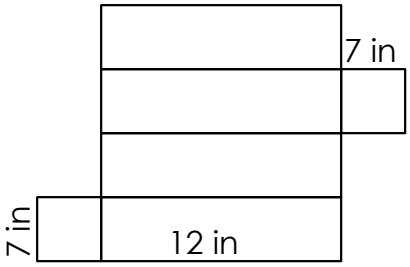

5)

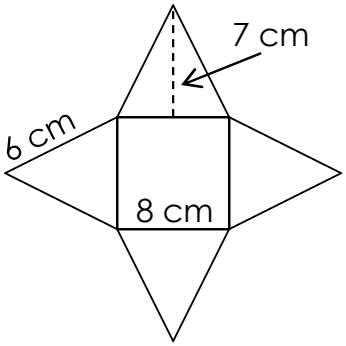

6)

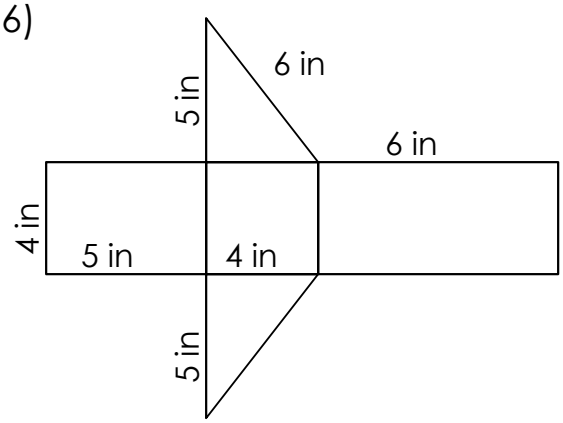